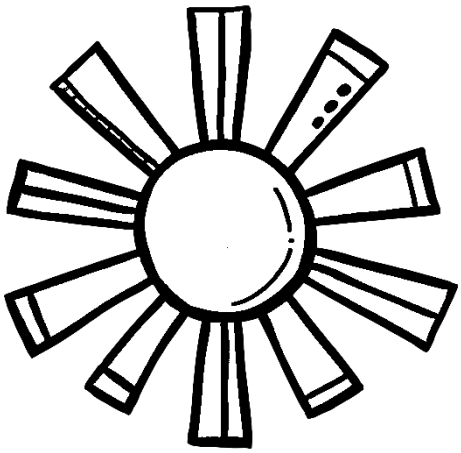

second grade

Math review

name: _____

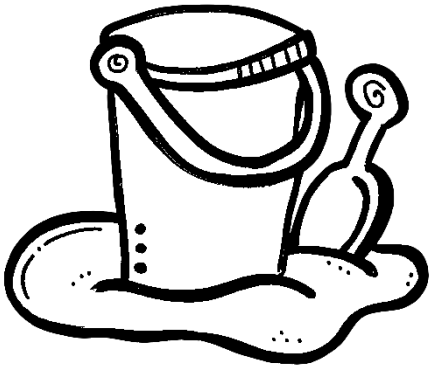

©brittany&lindsey

ten more

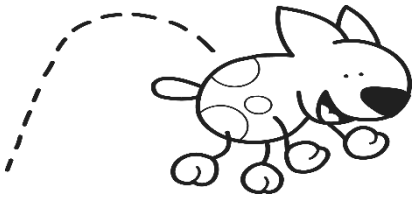

29 ☐

33 ☐

48 ☐

56 ☐

31 ☐

49 ☐

72 ☐

65 ☐

77 ☐

55 ☐

44 ☐

63 ☐

70 ☐

84 ☐

©brittany&lindsey

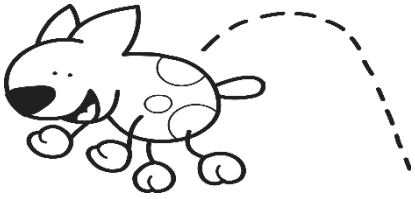

ten less

☐	51	☐	65
☐	63	☐	47
☐	78	☐	35
☐	46	☐	64
☐	31	☐	93
☐	89	☐	80
☐	92	☐	74

©brittany&lindsey

HOW LONG?

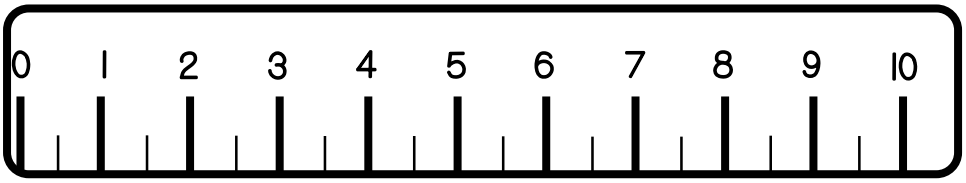

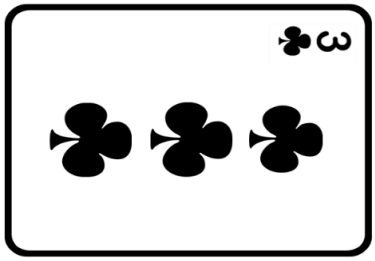

The card is _____ cm long

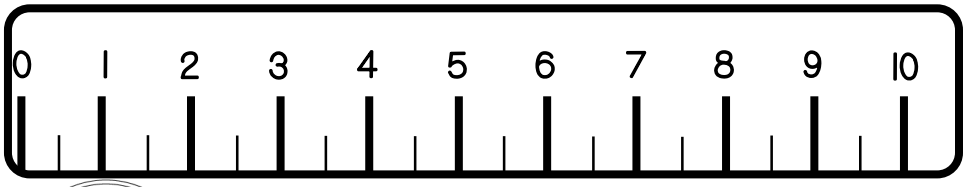

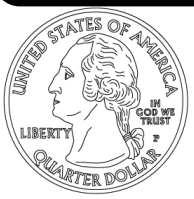

The quarter is _____ cm long

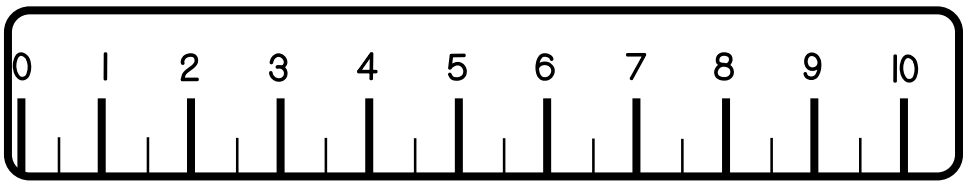

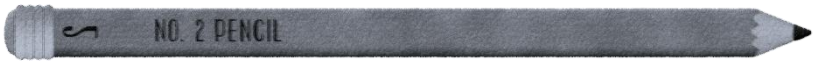

The pencil is _____ cm long

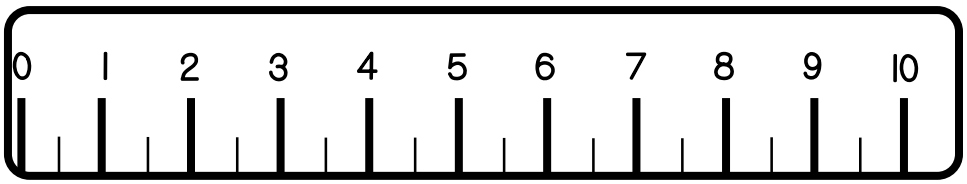

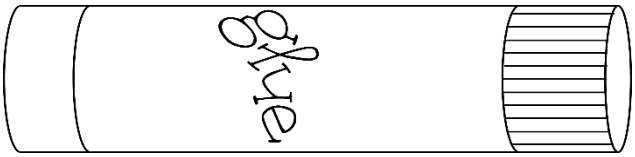

The glue stick is _____ cm long

©brittany&lindsey

HOW MUCH?

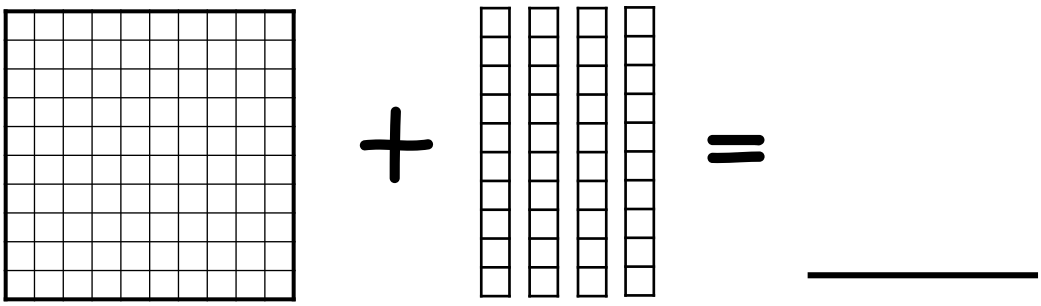

_____

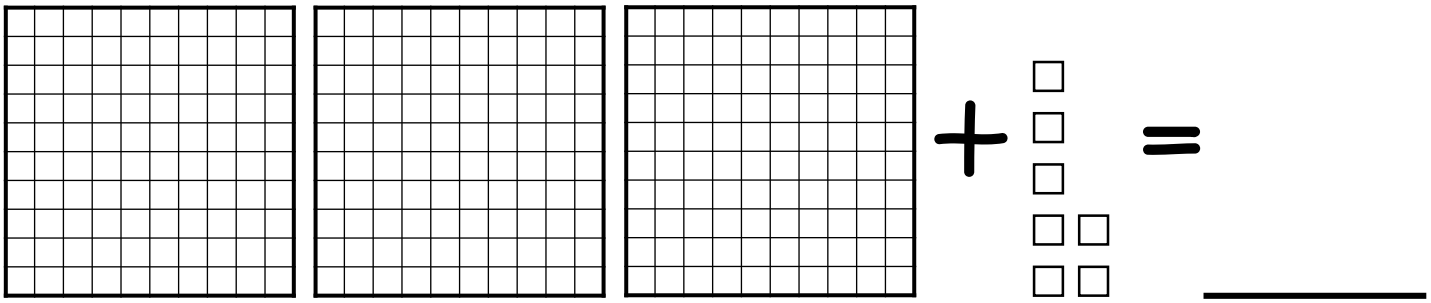

_____

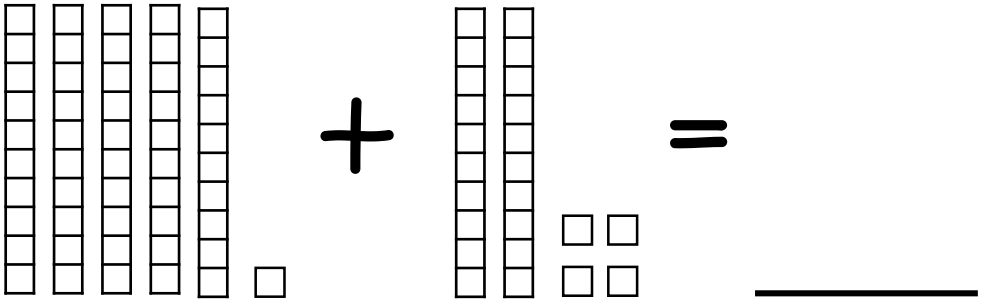

_____

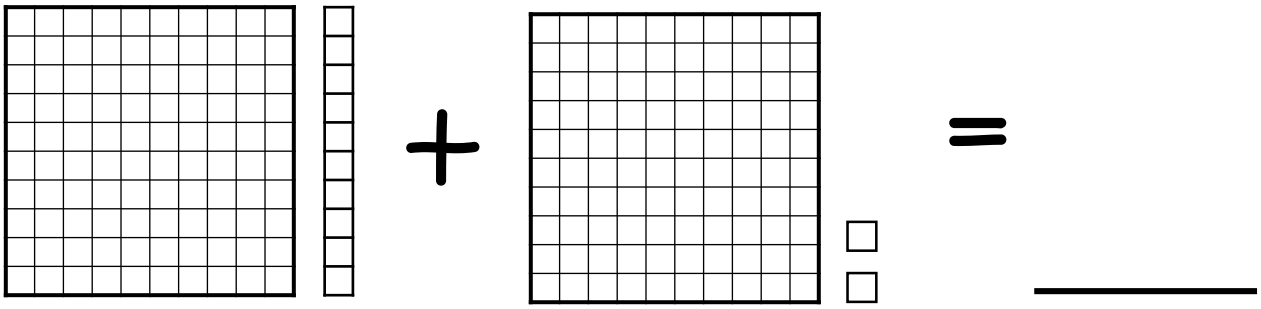

_____

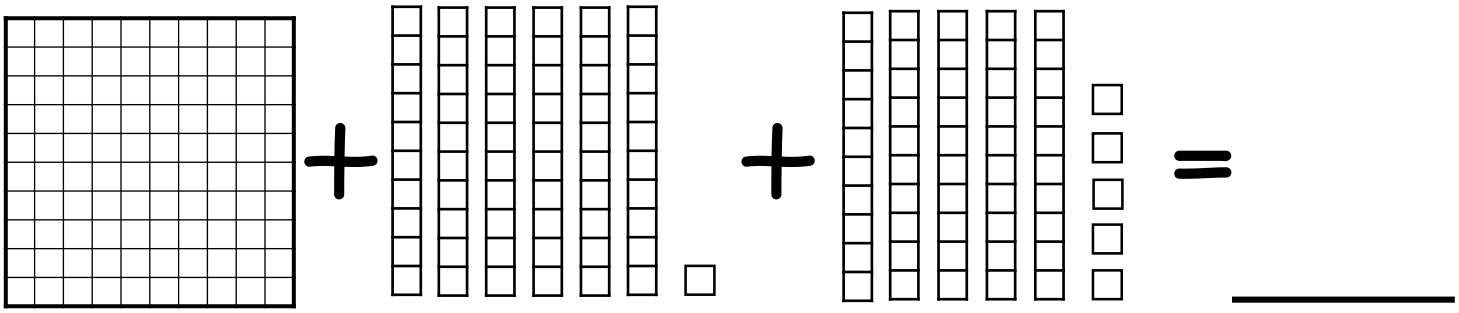

_____

©brittany&lindsey

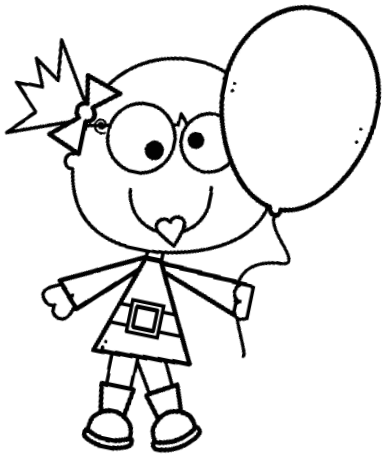

Greater than, Less than, or Equal?

Use symbols to fill in the squares

> < =

100 ☐ 300

350 ☐ 620

455 ☐ 455

519 ☐ 391

699 ☐ 499

704 ☐ 440

©brittany&lindsey

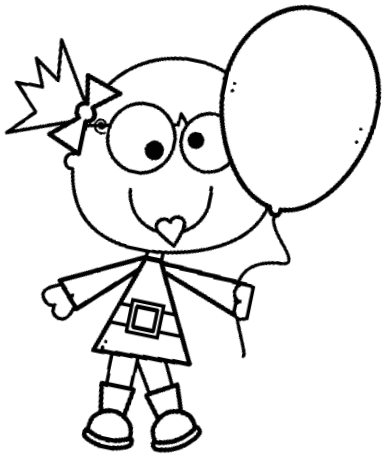

Greater than, Less than, or Equal?

Use symbols to fill in the squares

> < =

378 ☐ 500

679 ☐ 567

112 ☐ 780

555 ☐ 555

907 ☐ 207

444 ☐ 999

©brittany&lindsey

time MAtCH

Draw lines to connect the time with the correct clock

4:15

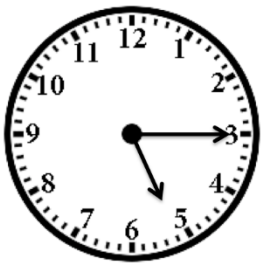

4:45

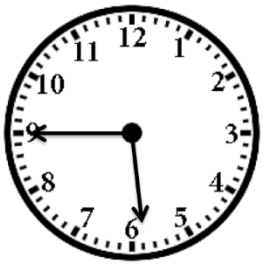

5:15

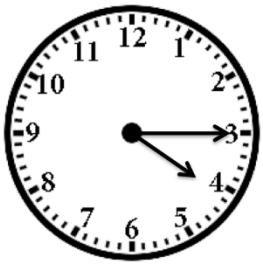

5:45

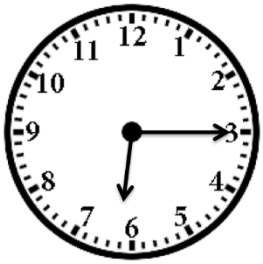

6:15

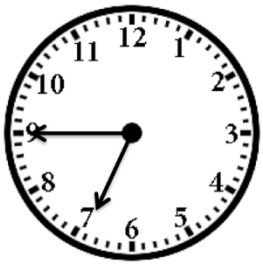

6:45

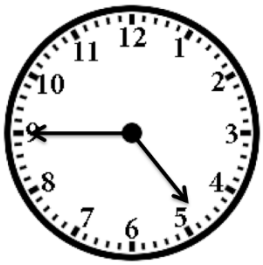

©brittany&lindsey

time MAtCH

Draw lines to connect the time with the correct clock

5:20

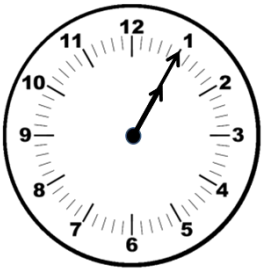

11:55

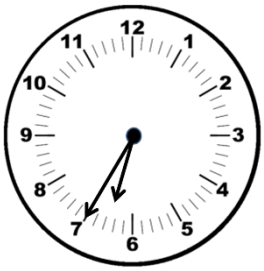

4:10

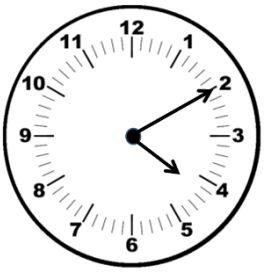

1:05

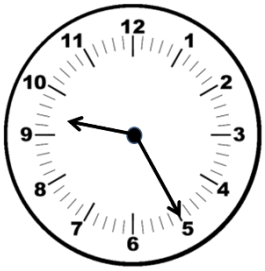

9:25

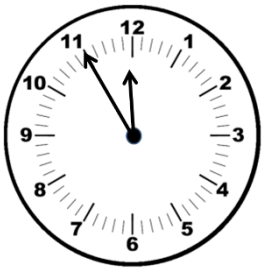

6:35

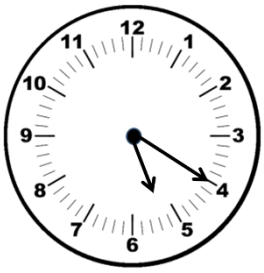

©brittany&lindsey

BUILD THE CLOCKS

Draw arms on the clocks to show the correct time

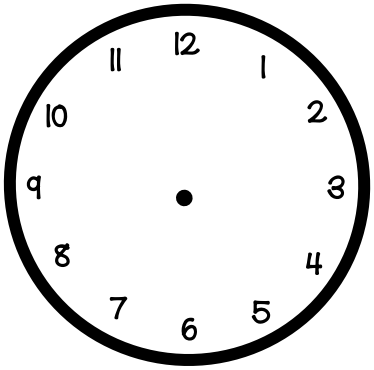

12:45

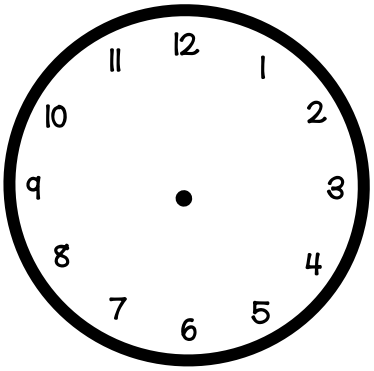

6:45

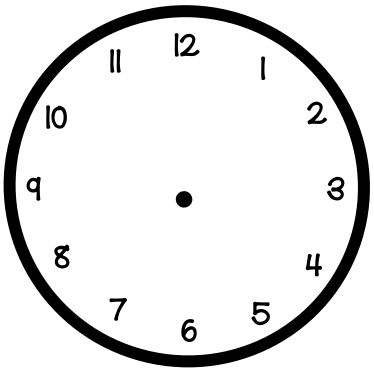

3:15

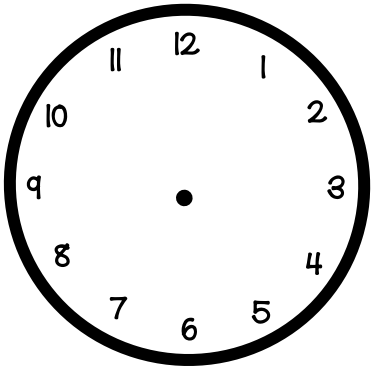

1:15

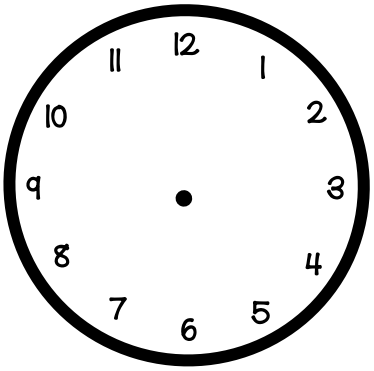

5:15

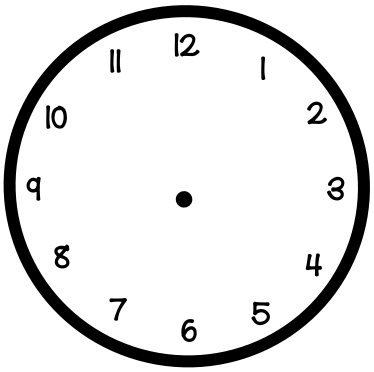

11:15

©brittany&lindsey

BUILD THE CLOCKS

Draw arms on the clocks to show the correct time

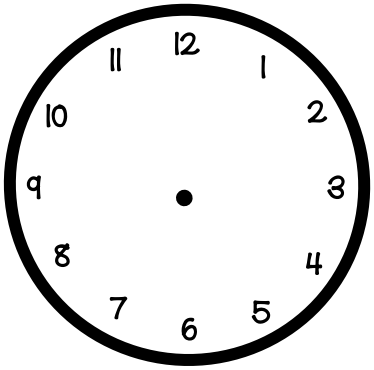

4:10

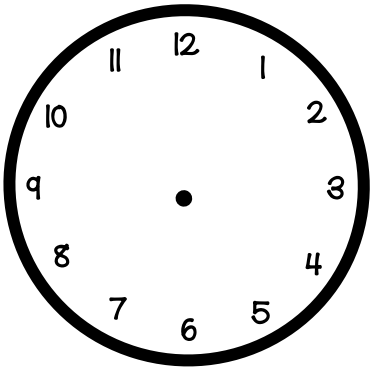

7:40

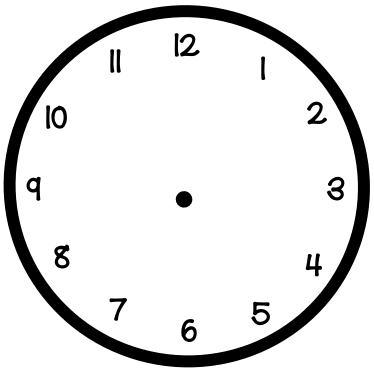

9:25

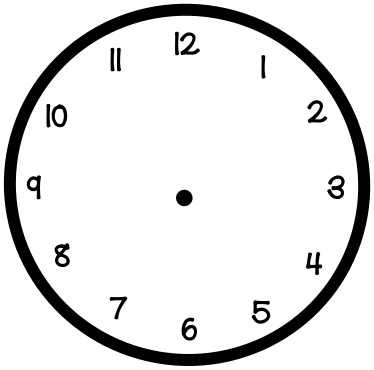

8:40

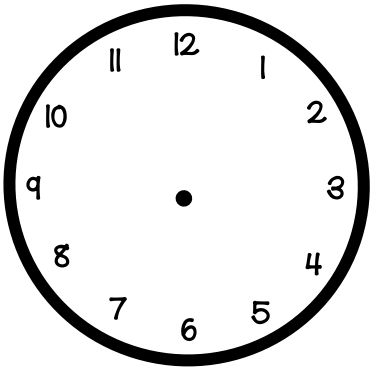

12:55

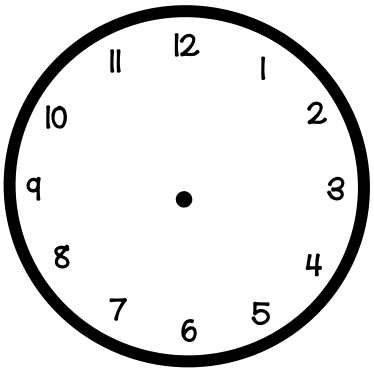

1:05

©brittany&lindsey

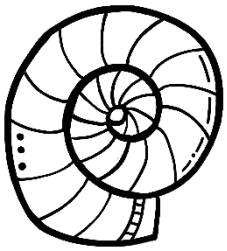

Count up by 5

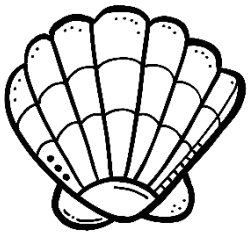

5 ___ ___ ___ ___ ___

90 ___ ___ ___ ___ ___

140 ___ ___ ___ ___ ___

200 ___ ___ ___ ___ ___

©brittany&lindsey

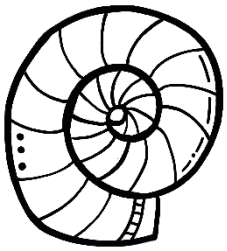

Count up by 10

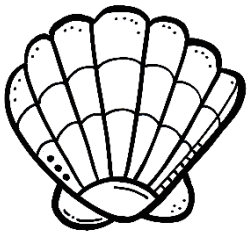

10 ___ ___ ___ ___ ___

70 ___ ___ ___ ___ ___

200 ___ ___ ___ ___ ___

370 ___ ___ ___ ___ ___

©brittany&lindsey

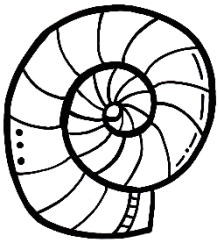

Count up by 100

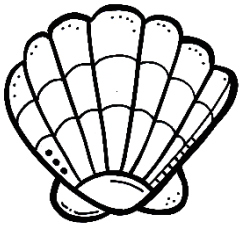

100 ___ ___ ___ ___ ___

98 ___ ___ ___ ___ ___

213 ___ ___ ___ ___ ___

467 ___ ___ ___ ___ ___

©brittany&lindsey

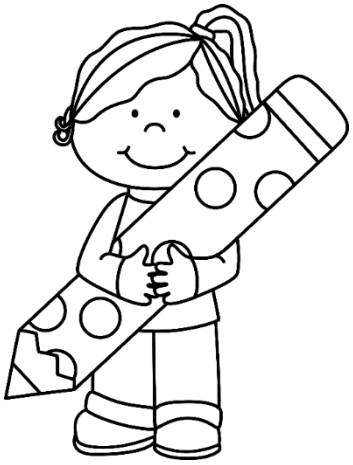

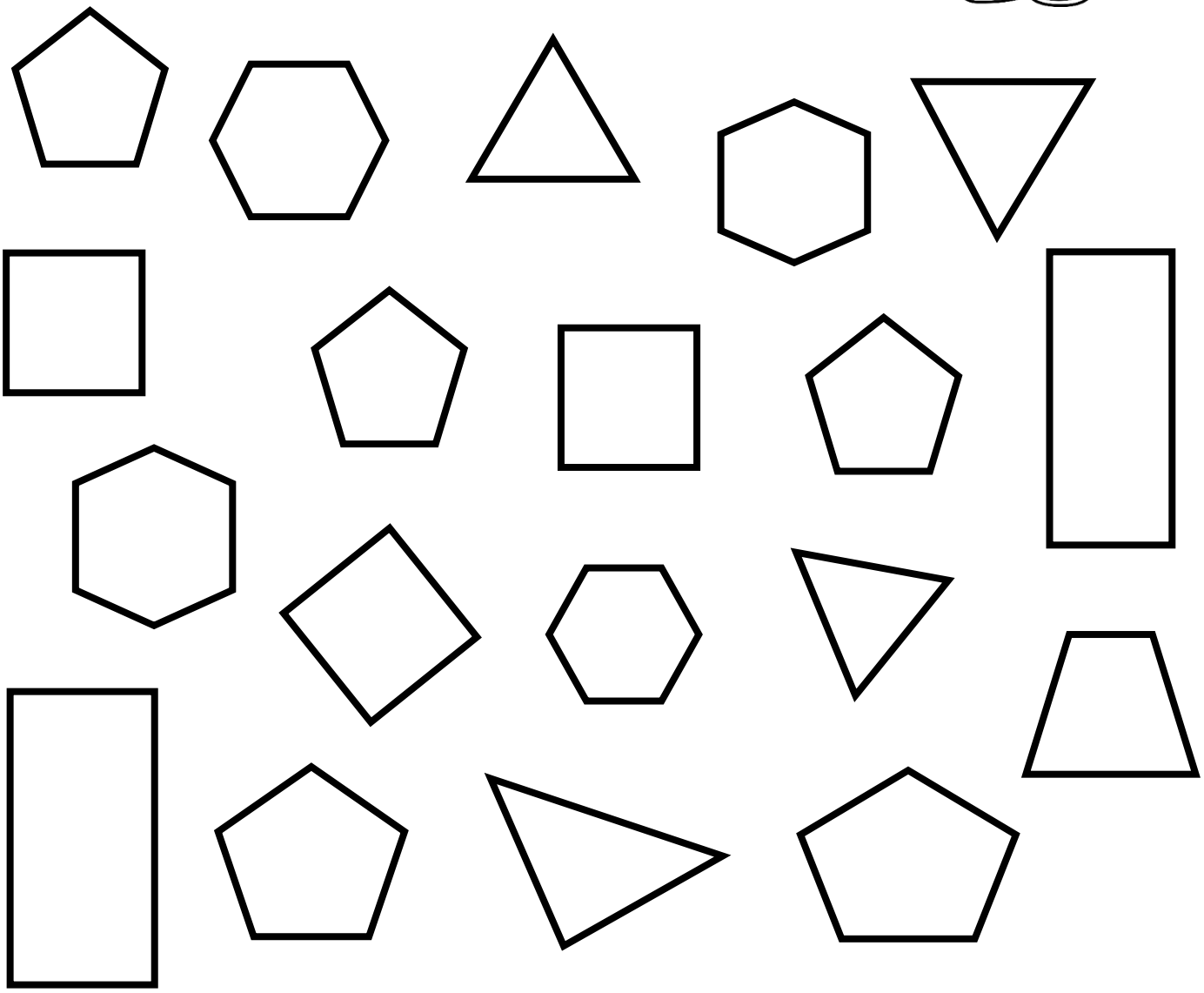

Color the triangles blue

Color the pentagons red

Color the hexagons green

Color the quadrilaterals yellow

There are:

_____ triangles

_____ pentagons

_____ hexagons

_____ quadrilaterals

©brittany&lindsey

building arrays

draw rows of dots to build the array for each addition equation, then find the total

2 + 2 + 2 = ☐

5 + 5 = ☐

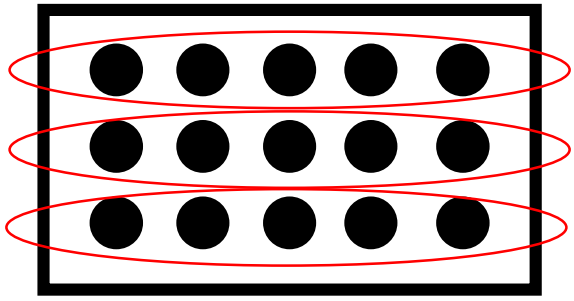

example:

5 + 5 + 5 = 15

3 + 3 + 3 + 3 = ☐

1 + 1 + 1 + 1 + 1 = ☐

©brittany&lindsey

building arrays

draw rows of dots to build the array for each addition equation, then find the total

7 + 7 + 7 = ☐

6 + 6 + 6 = ☐

8 + 8 = ☐

3 + 3 + 3 + 3 + 3 = ☐

4 + 4 + 4 + 4 = ☐

©brittany&lindsey

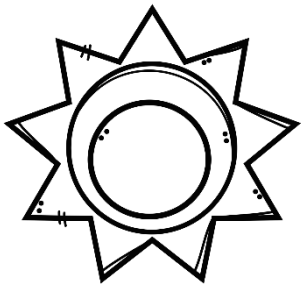

Summer Word Problems

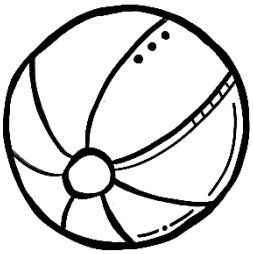

Jill found 39 seashells on the beach and her friend Allie found 26. How many did they find together?

Answer:

Jack has 53 popsicles in his freezer. If 18 of them are blue and the rest are green, how many are green?

Answer:

Emma picked 67 strawberries. Then her little brother ate 35 of them. How many strawberries does Emma have left?

Answer:

©brittany&lindsey

SEARCH FOR 10!

Circle all the numbers with a sum of 10 that are connected (share a side or a corner)

10	0	1	3	7	4	5	6
2	6	9	10	2	6	5	4
8	4	5	8	0	3	2	8
9	1	5	8	9	5	7	9
10	2	1	2	1	5	8	1
8	0	9	6	4	2	7	3

©brittany&lindsey

SeARCH fOR 20!

Circle all the numbers with a sum of 20 that are connected (share a side or a corner)

10	10	11	6	14	7	5	6
12	6	9	10	2	13	14	15
8	14	5	18	10	17	2	18
19	1	15	8	9	15	3	13
20	2	4	11	12	5	9	7
0	18	16	19	1	11	8	12

©brittany&lindsey

SEARCH FOR 100!

Circle all the numbers with a sum of 100 that are connected (share a side or a corner)

60	40	10	30	70	40	50	60
20	100	90	100	20	60	50	40
80	0	50	80	0	30	10	90
90	10	50	80	90	50	70	20
100	20	40	20	10	50	80	80
80	0	60	90	10	20	70	30

©brittany&lindsey

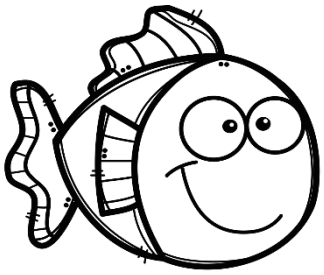

Addition Practice

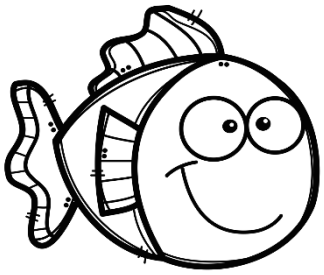

12 + 36 =	25 + 42 =
41 + 21 =	55 + 30 =
66 + 23 =	78 + 21 =

©brittany&lindsey

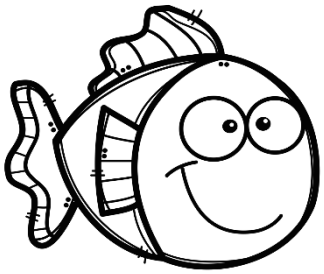

Addition Practice

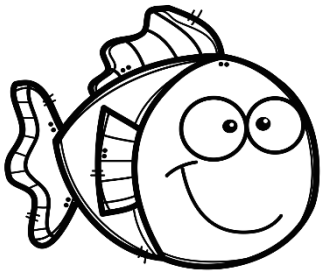

405 + 115 =	490 + 282 =
510 + 220 =	548 + 300 =
675 + 225 =	718 + 171 =

©brittany&lindsey

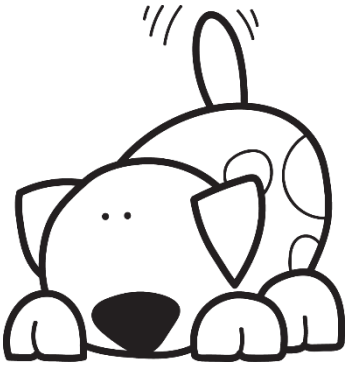

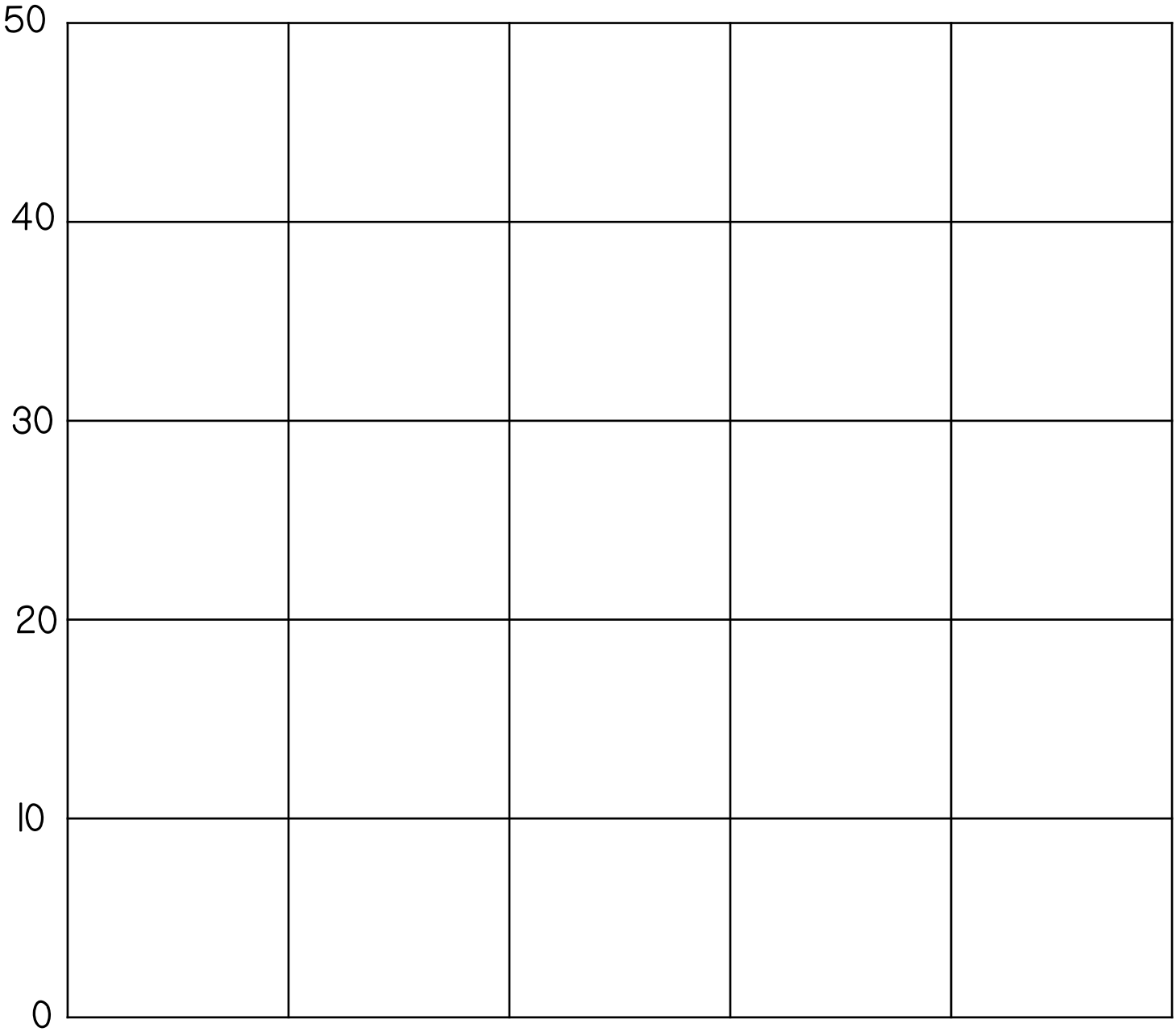

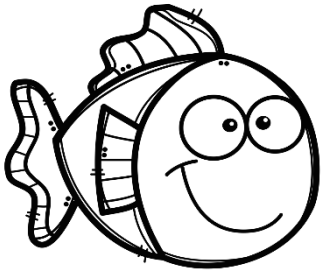

100 children were asked what their favorite pet was.
Create a bar graph using the responses below

Cat	20 students
Dog	40 students
Snake	10 students
Fish	15 students
Hamster	15 students

Subtraction Practice

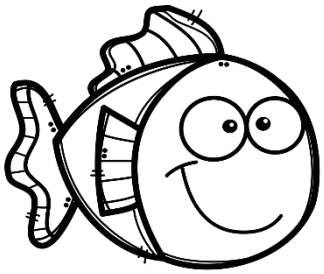

52 – 32 =	65 - 40 =
47 - 21 =	70 - 60 =
66 - 37 =	72 - 16 =

©brittany&lindsey

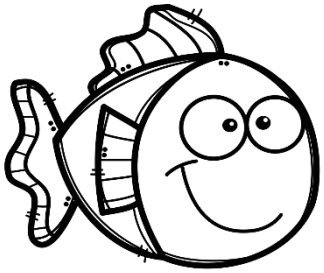

Subtraction Practice

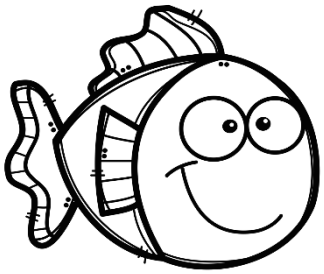

400 - 250 =	590 - 380 =
710 - 120 =	358 – 343 =
805 - 467 =	998 - 499 =

©brittany&lindsey

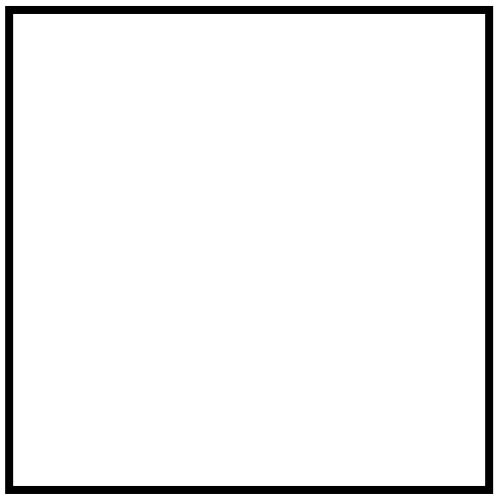

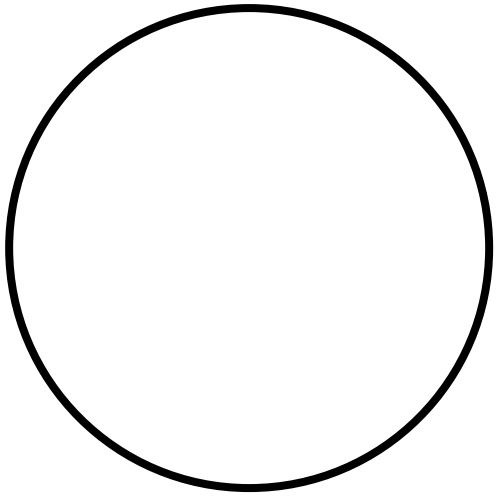

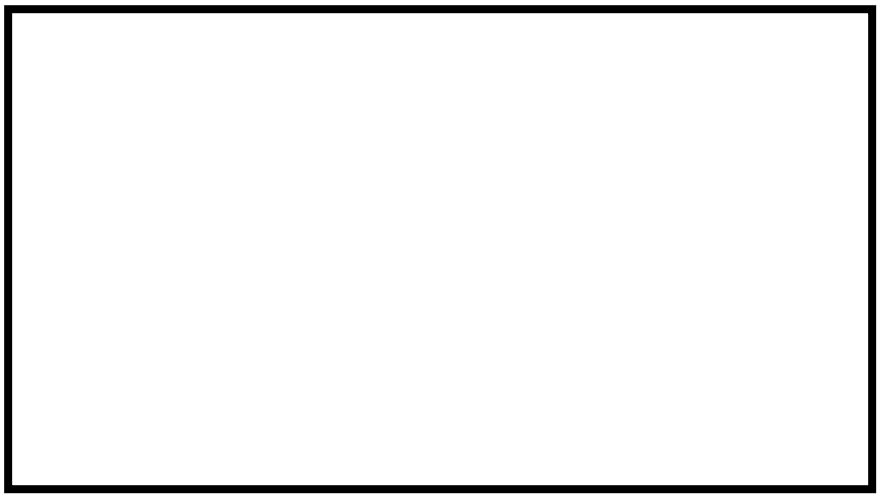

Draw lines to divide the shapes into **halves**

Then color **half** of each shape

©brittany&lindsey

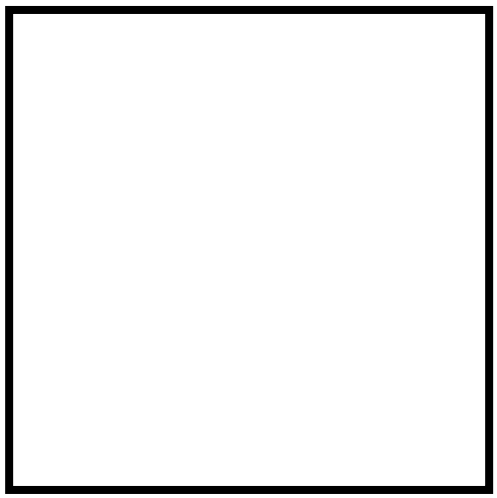

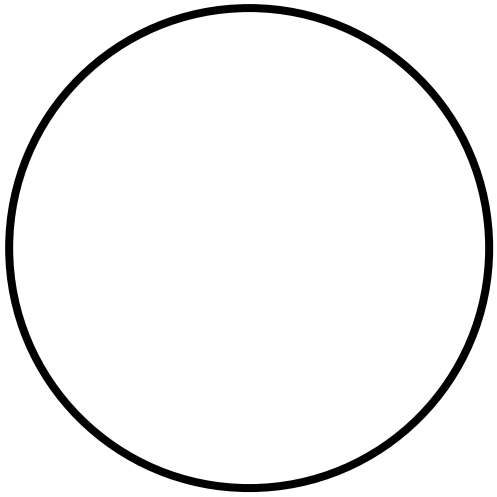

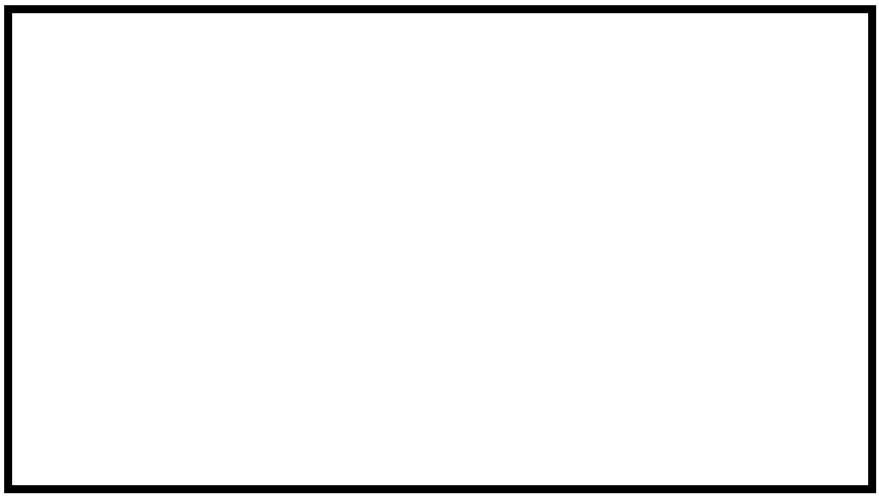

Draw lines to divide the shapes into <u>thirds</u>

Then color a <u>third</u> of each shape

©brittany&lindsey

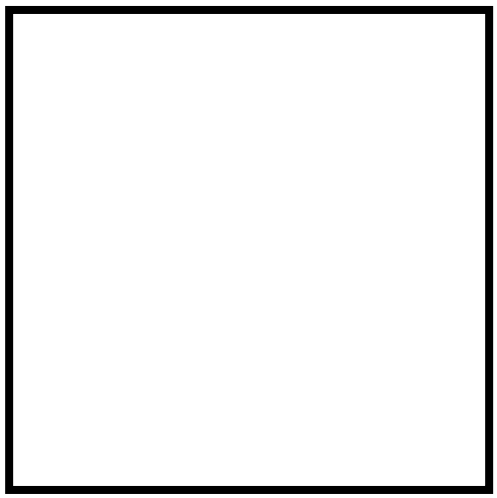

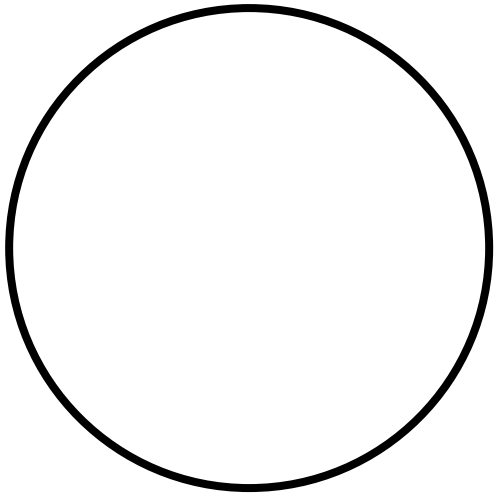

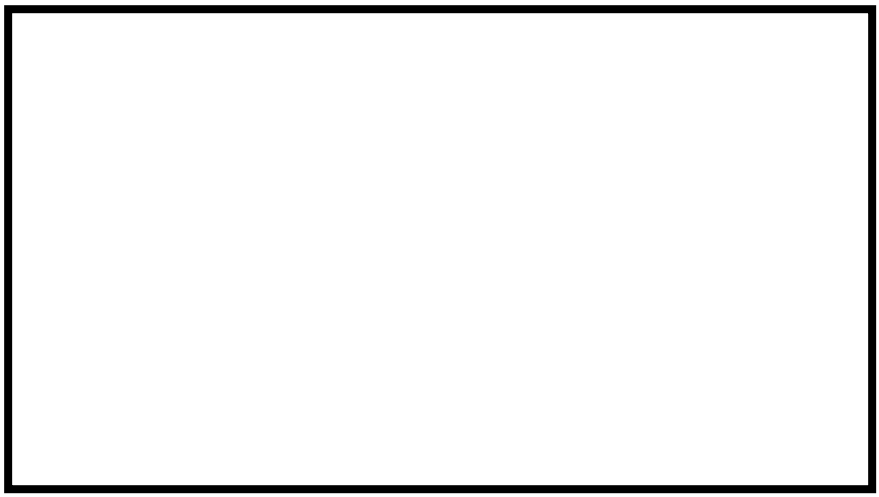

Draw lines to divide the shapes into <u>fourths</u>

Then color a <u>fourth</u> of each shape

©brittany&lindsey

$$ HOW MUCH MONEY? $$

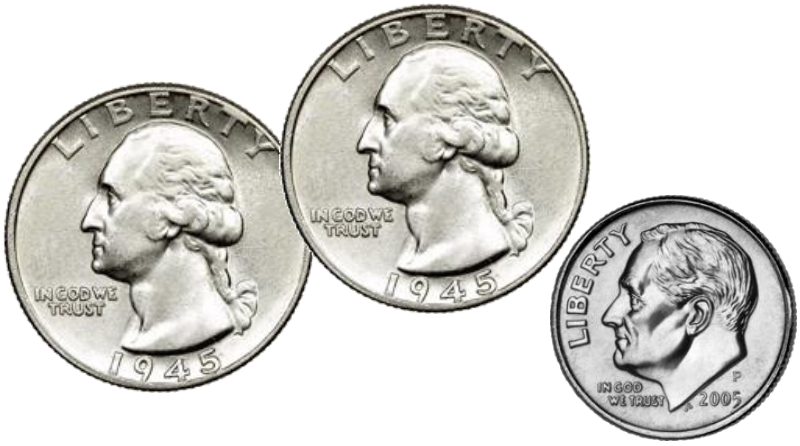

$_ • _ _

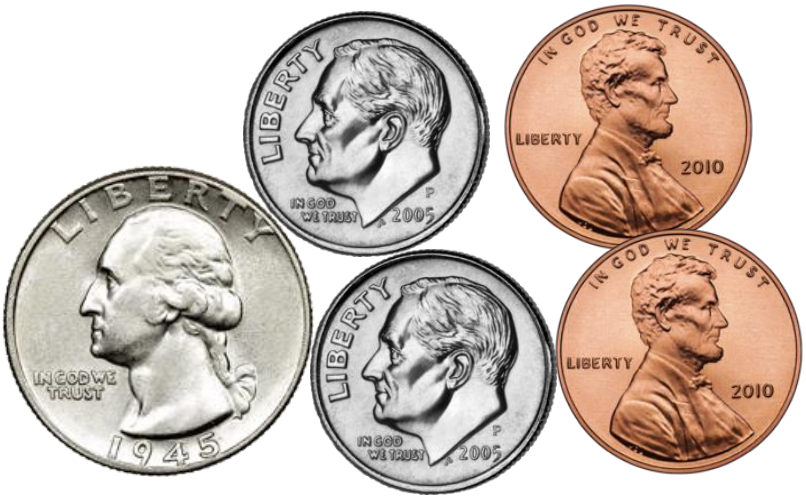

$_ • _ _

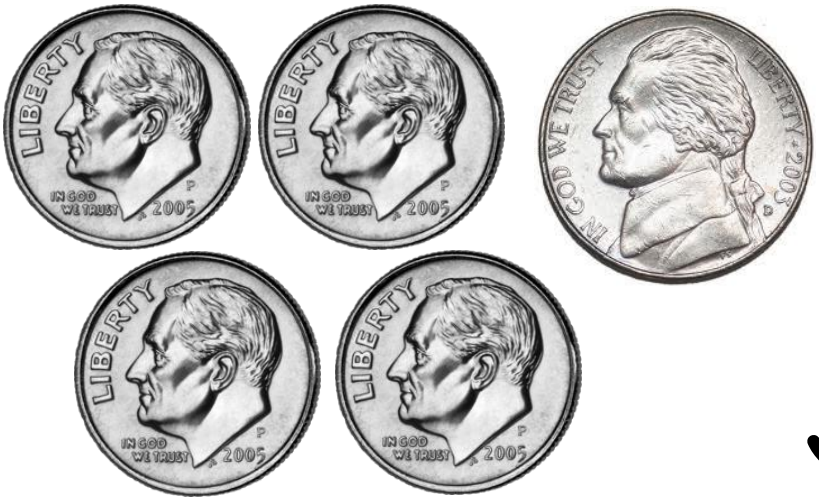

$_ • _ _

©brittany&lindsey

$$ HOW MUCH MONEY? $$

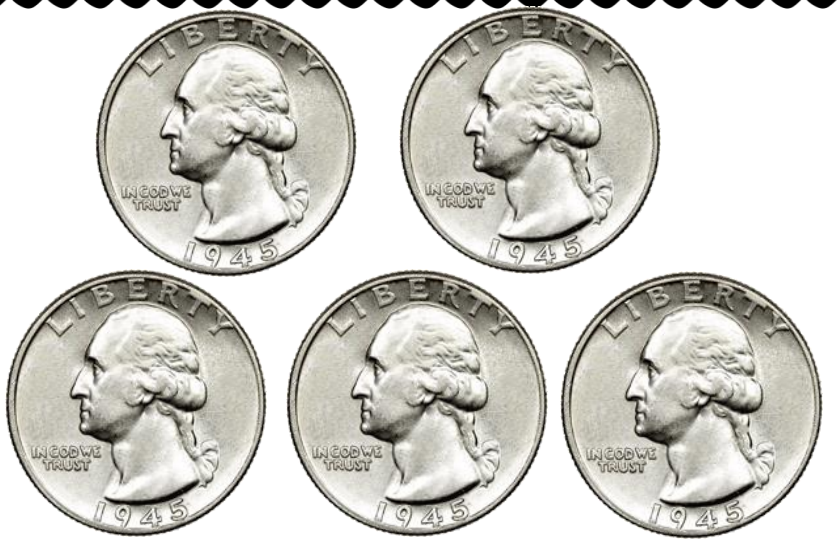

$_ • _ _

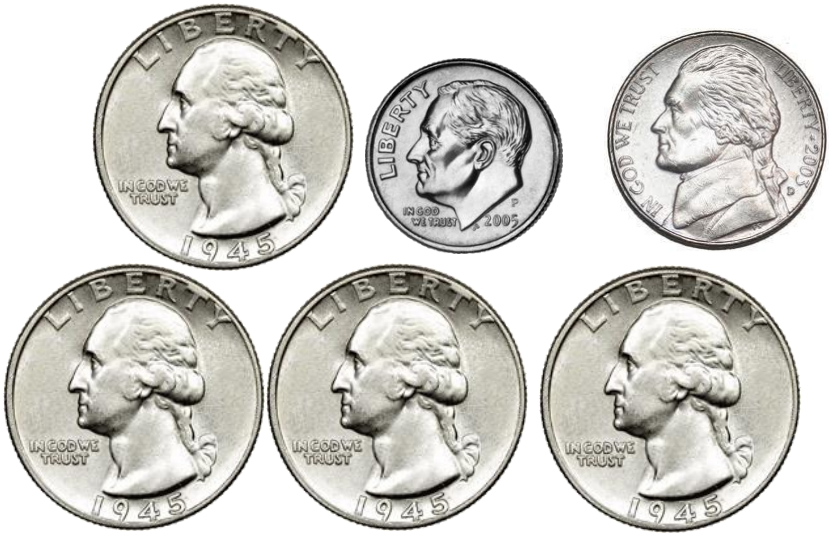

$_ • _ _

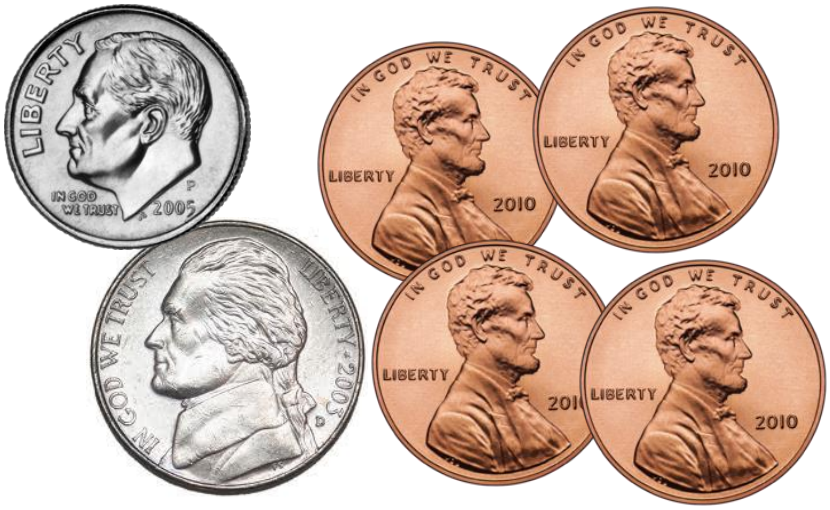

$_ • _ _

©brittany&lindsey

Answer Key

ten more

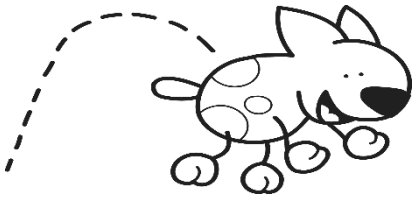

29	39	65	75
33	43	77	87
48	58	55	65
56	66	44	54
31	41	63	73
49	59	70	80
72	82	84	94

©brittany&lindsey

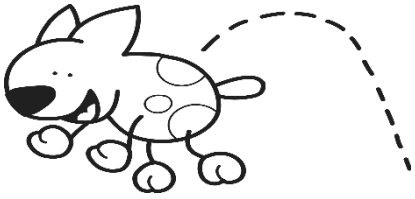

ten less

41	51
53	63
68	78
36	46
21	31
79	89
82	92

55	65
37	47
25	35
54	64
83	93
70	80
64	74

©brittany&lindsey

HOW LONG?

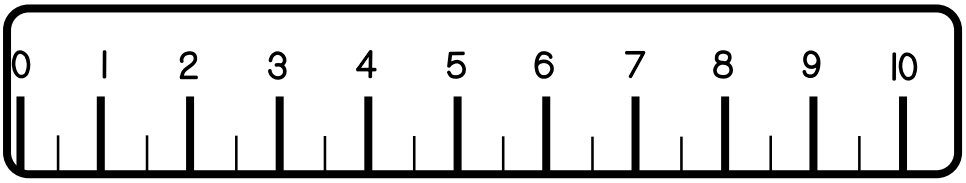

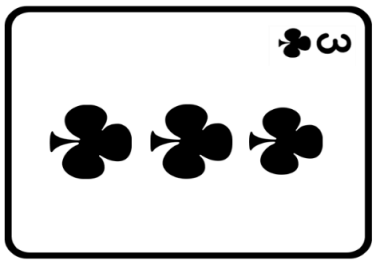

The card is 4 cm long

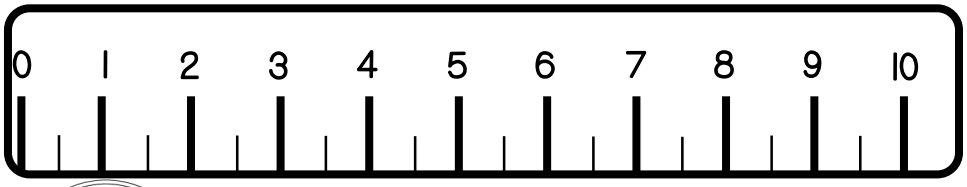

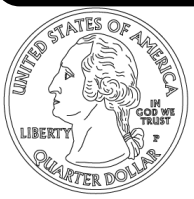

The quarter is 2 cm long

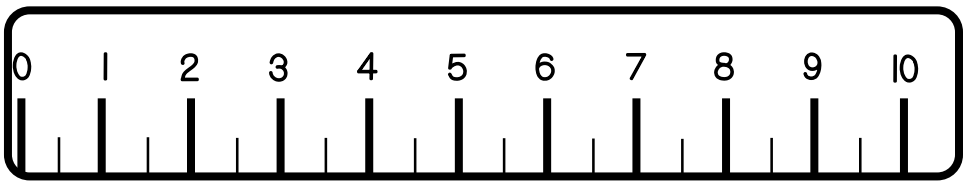

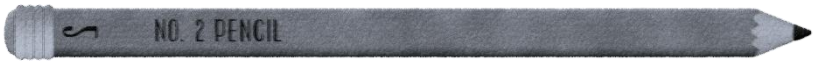

The pencil is 9 cm long

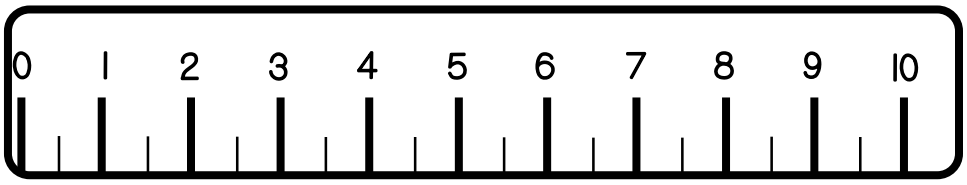

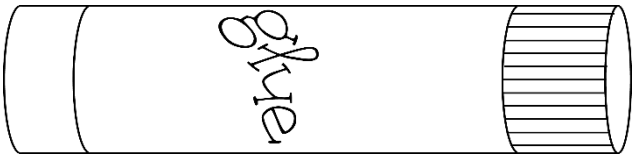

The glue stick is 7 cm long

HOW MUCH?

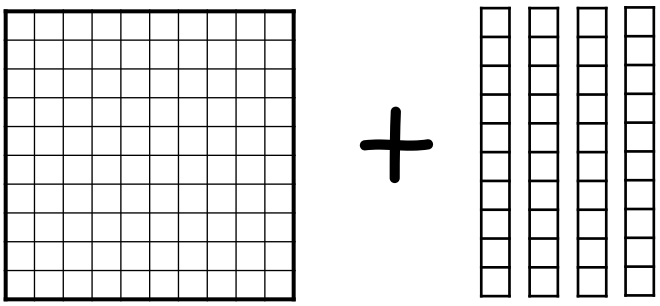

140

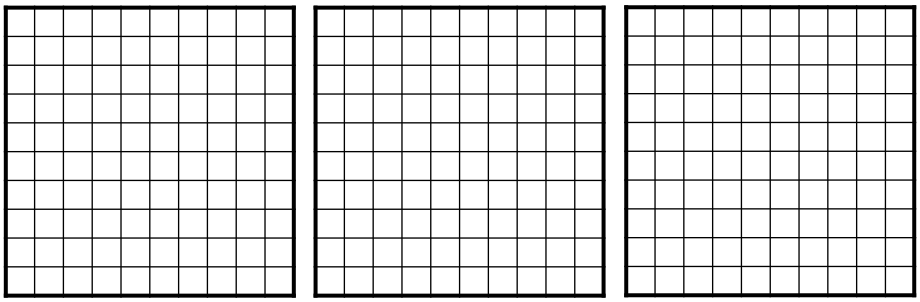

307

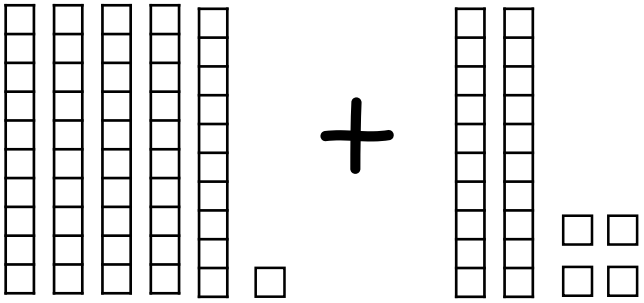

75

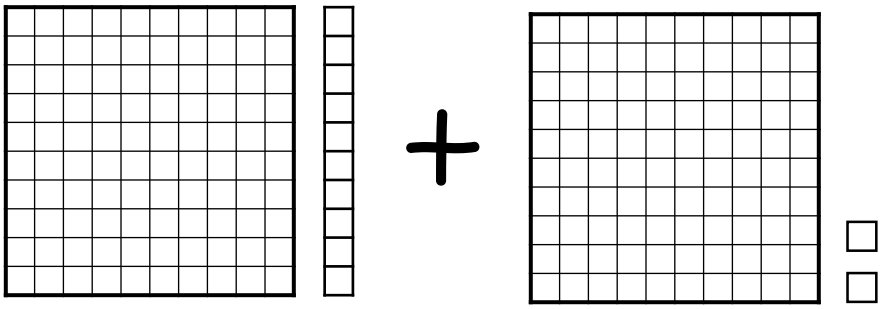

212

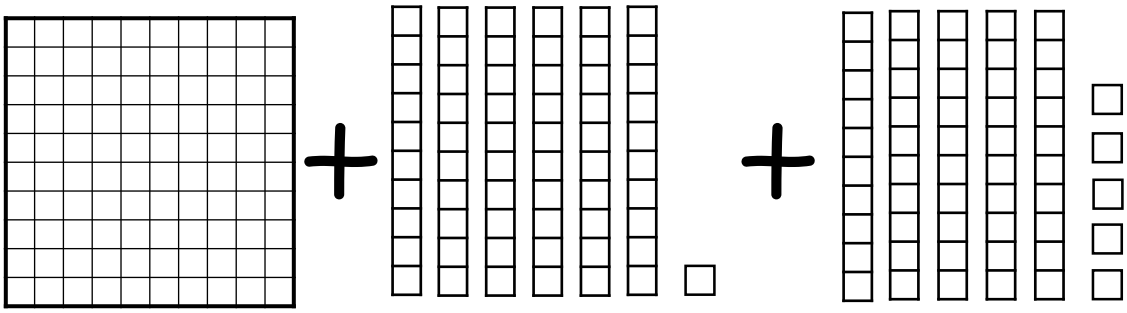

216

©brittany&lindsey

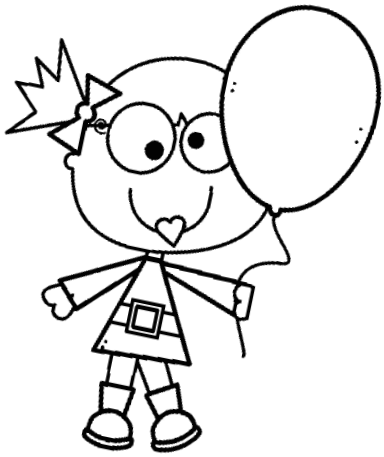

Greater than, Less than, or Equal?

Use symbols to fill in the squares

> < =

100 [<] 300

350 [<] 620

455 [=] 455

519 [>] 391

699 [>] 499

704 [>] 440

©brittany&lindsey

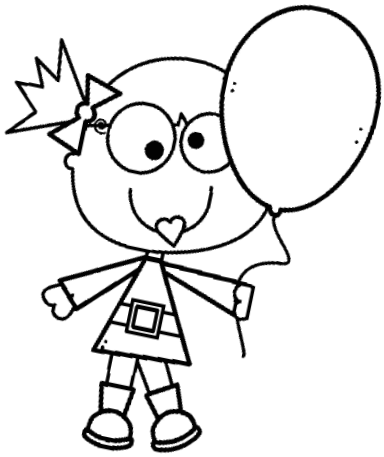

Greater than, Less than, or Equal?

Use symbols to fill in the squares

> < =

378 [<] 500

679 [>] 567

112 [<] 780

555 [=] 555

907 [>] 207

444 [<] 999

©brittany&lindsey

time MAtCH

Draw lines to connect the time with the correct clock

4:15

4:45

5:15

5:45

6:15

6:45

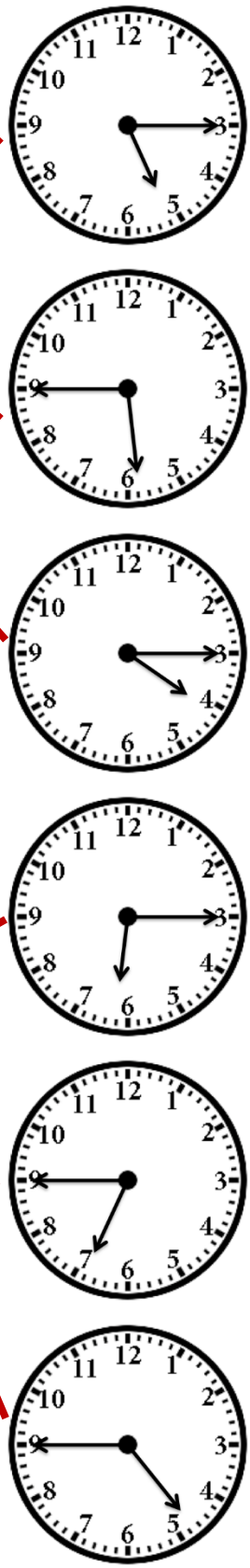

©brittany&lindsey

time MAtCH

Draw lines to connect the time with the correct clock

5:20

11:55

4:10

1:05

9:25

6:35

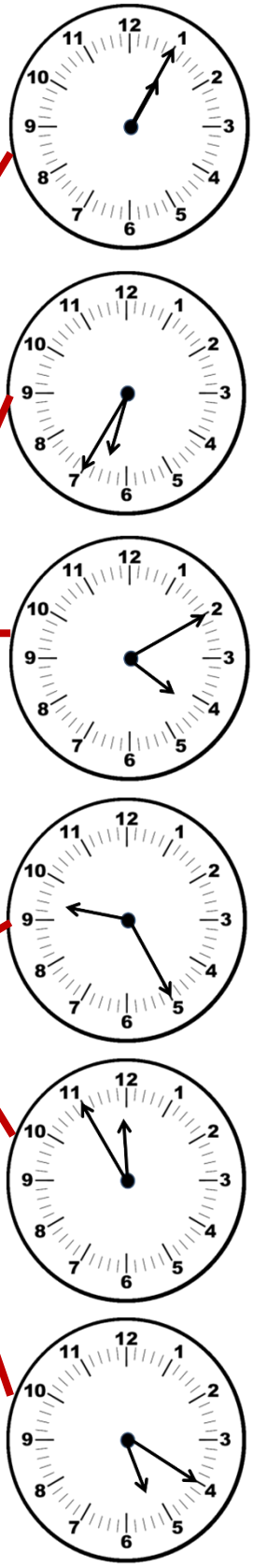

©brittany&lindsey

BUILD THE CLOCKS

Draw arms on the clocks to show the correct time

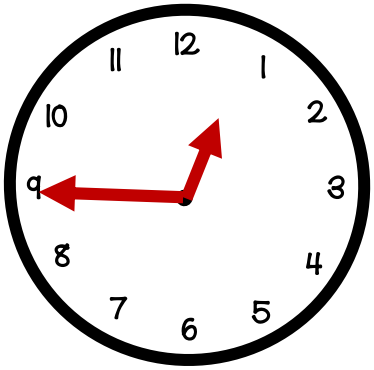

12:45

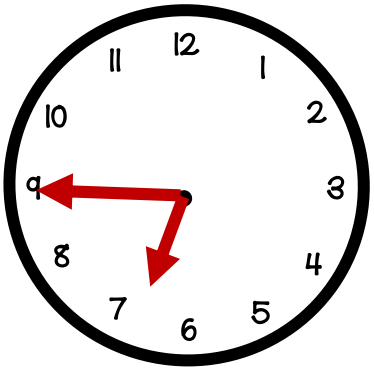

6:45

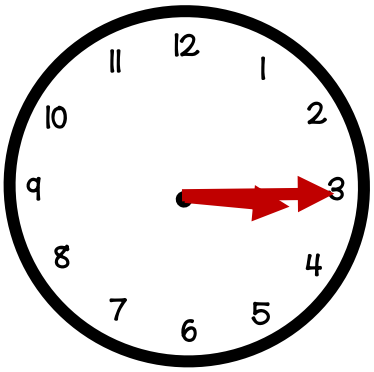

3:15

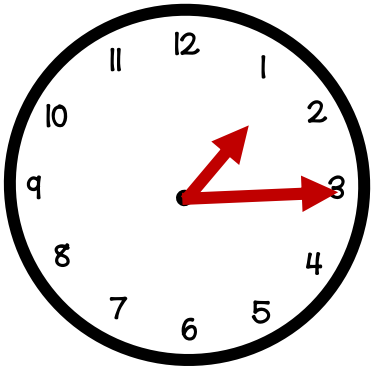

1:15

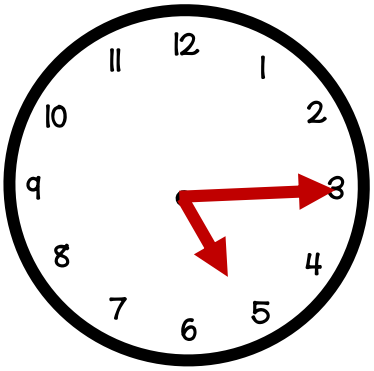

5:15

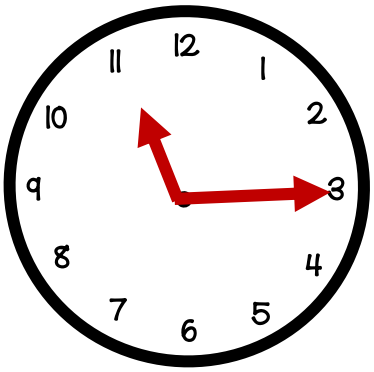

11:15

©brittany&lindsey

BUILD THE CLOCKS

Draw arms on the clocks to show the correct time

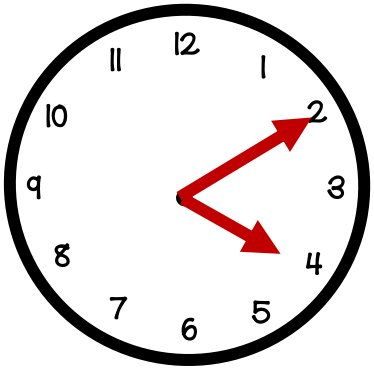

4:10

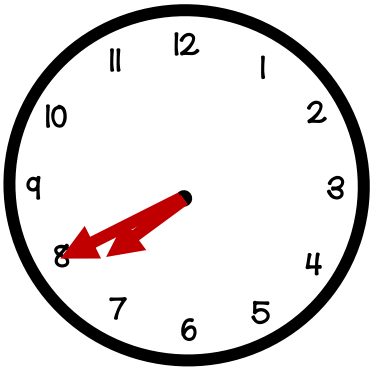

7:40

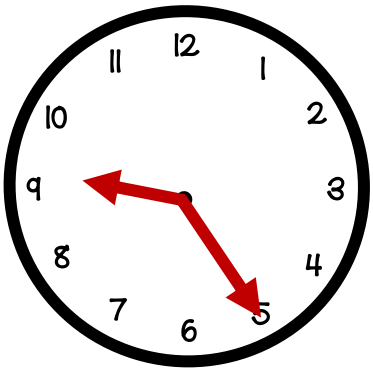

9:25

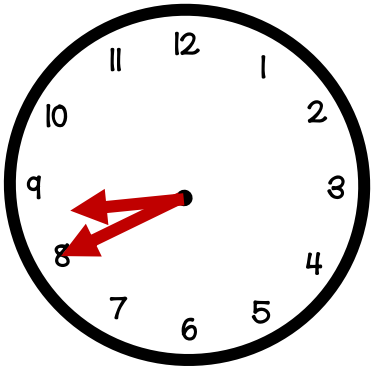

8:40

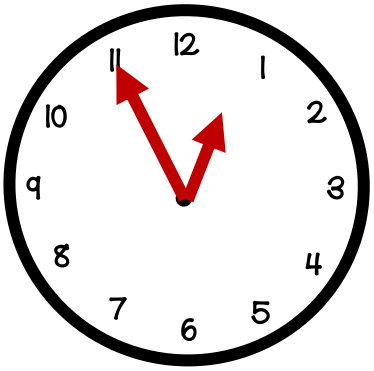

12:55

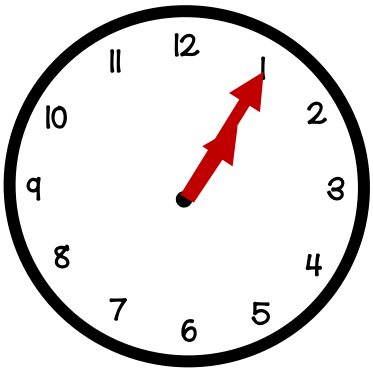

1:05

©brittany&lindsey

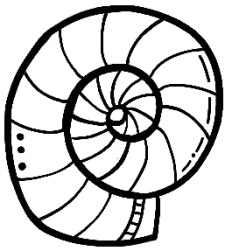

Count up by 5

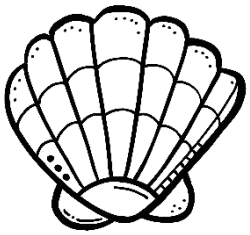

5	10	15	20	25	30
90	95	100	105	110	115
140	145	150	155	160	165
200	205	210	215	220	225

©brittany&lindsey

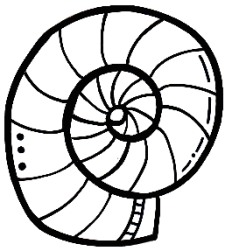

Count up by 10

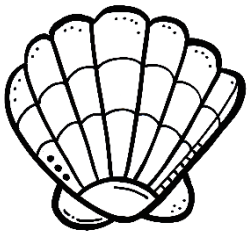

10	20	30	40	50	60
70	80	90	100	110	120
200	210	220	230	240	250
370	380	390	400	410	420

©brittany&lindsey

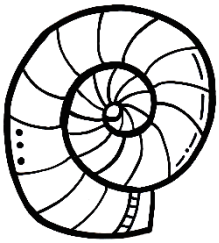

Count up by 100

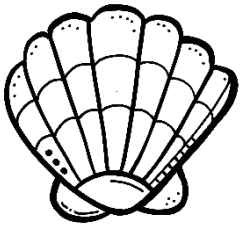

100	200	300	400	500	600
98	198	298	398	498	598
213	145	150	155	160	165
467	205	210	215	220	225

©brittany&lindsey

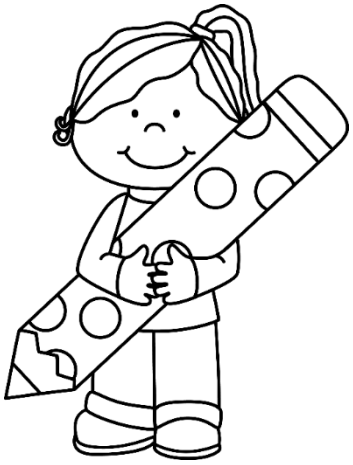

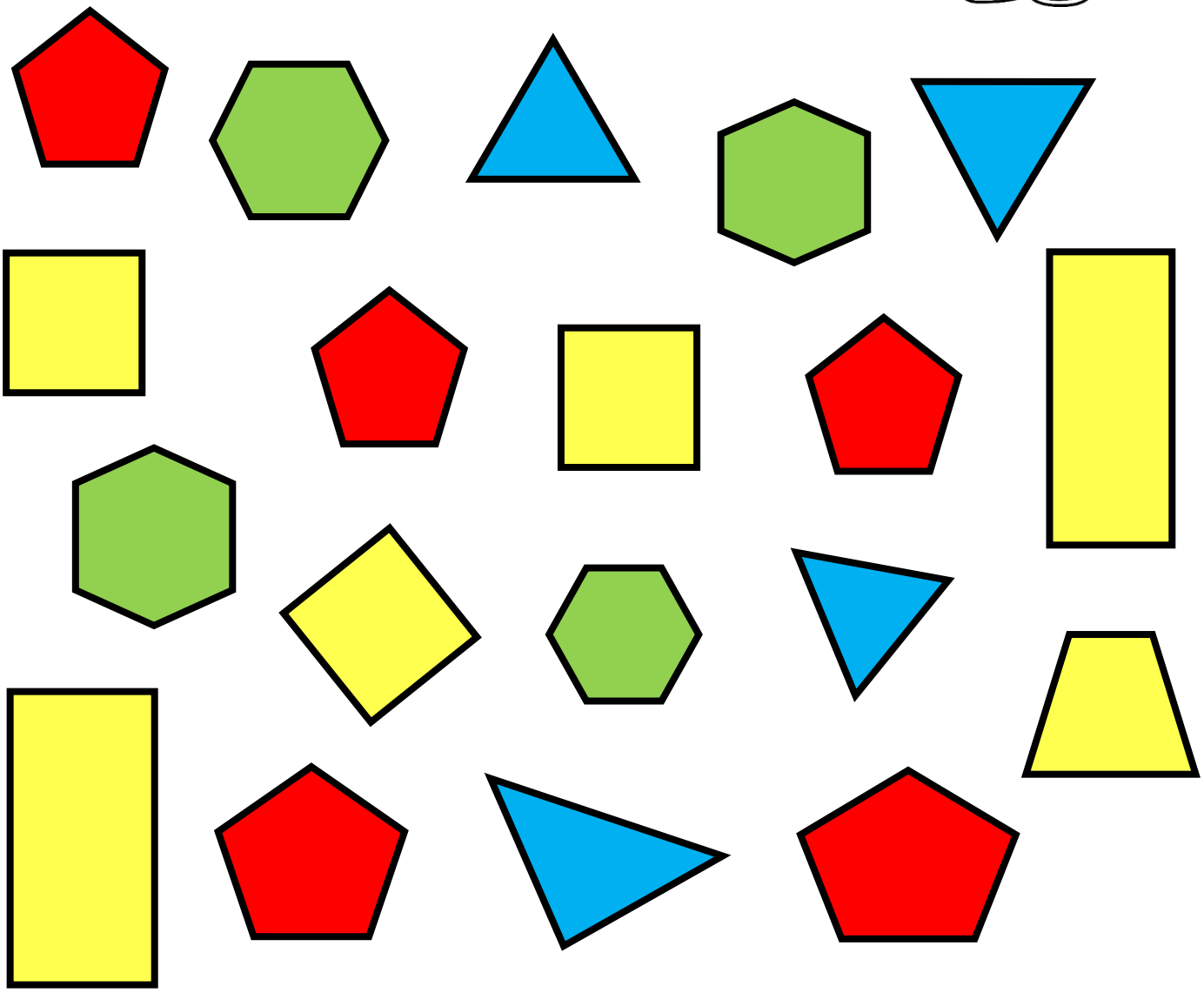

Color the triangles blue

Color the pentagons red

Color the hexagons green

Color the quadrilaterals yellow

There are...

4 triangles

4 hexagons

5 pentagons

6 quadrilaterals

©brittany&lindsey

building arrays

draw rows of dots to build the array for each addition equation, then find the total

2 + 2 + 2 = 6

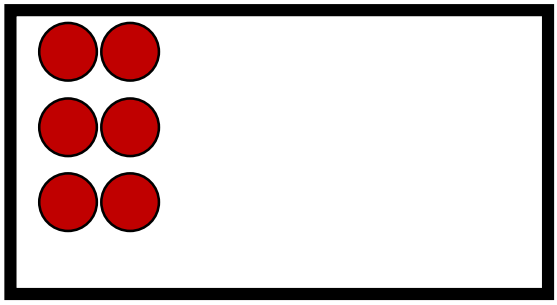

5 + 5 = 10

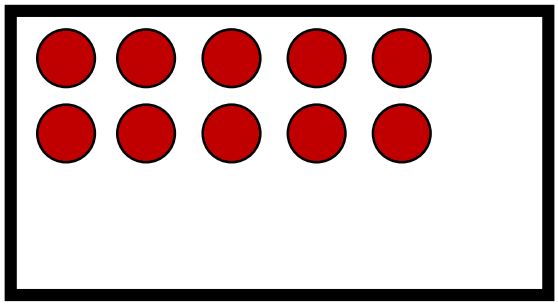

example:

5 + 5 + 5 = 15

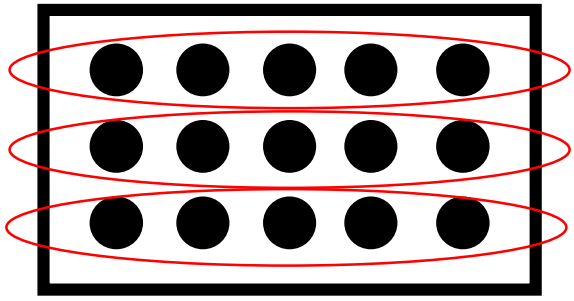

3 + 3 + 3 + 3 = 12

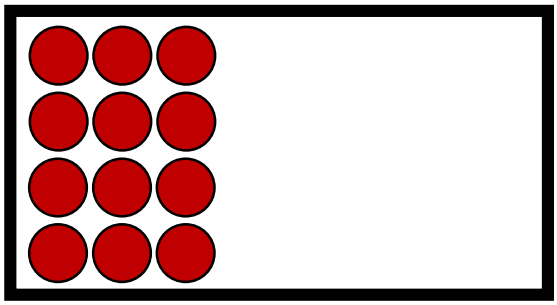

1 + 1 + 1 + 1 + 1 = 5

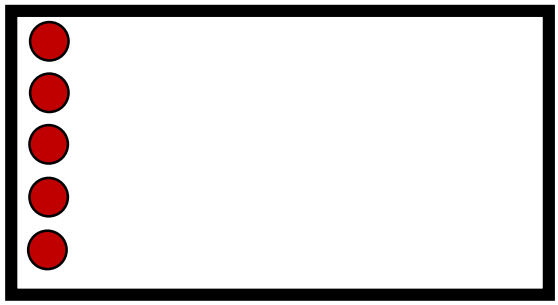

©brittany&lindsey

building arrays

draw rows of dots to build the array for each addition equation, then find the total

7 + 7 + 7 = 21

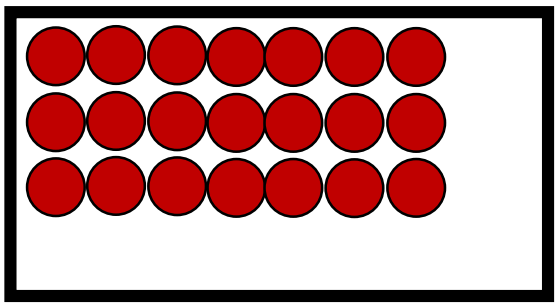

6 + 6 + 6 = 18

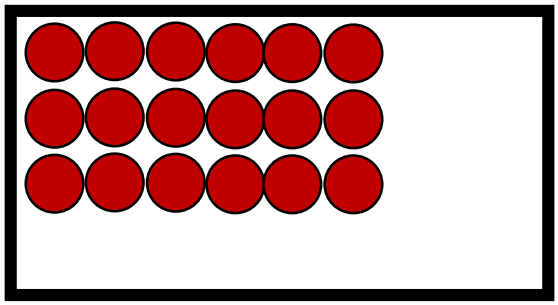

8 + 8 = 16

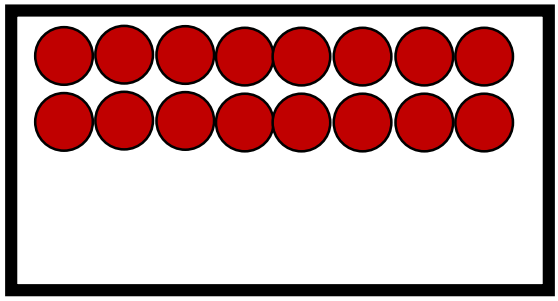

3 + 3 + 3 + 3 + 3 = 15

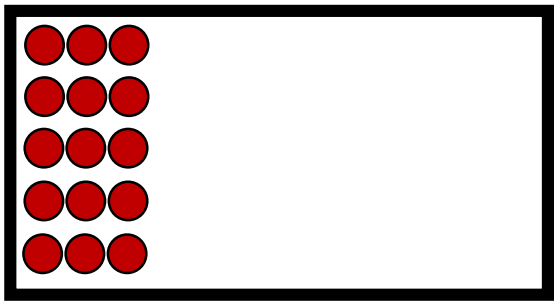

4 + 4 + 4 + 4 = 16

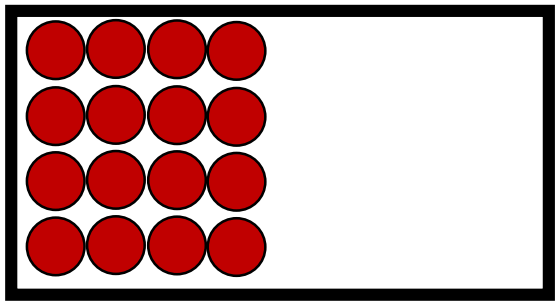

©brittany&lindsey

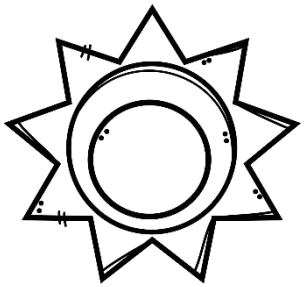

Summer Word Problems

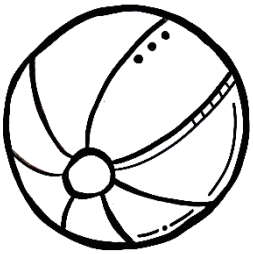

Jill found 39 seashells on the beach and her friend Allie found 26. How many did they find together?

Answer: 65 seashells

Jack has 53 popsicles in his freezer. If 18 of them are blue and the rest are green, how many are green?

Answer: 35 are green

Emma picked 67 strawberries. Then her little brother ate 35 of them. How many strawberries does Emma have left?

Answer: 32 strawberries

©brittany&lindsey

SEARCH FOR 10!

Circle all the numbers with a sum of 10 that are connected (share a side or a corner)

10	0	1	3	7	4	5	6
2	6	9	10	2	6	5	4
8	4	5	8	0	3	2	8
9	1	5	8	9	5	7	9
10	2	1	2	1	5	8	1
8	0	9	6	4	2	7	3

©brittany&lindsey

SEARCH FOR 20!

Circle all the numbers with a sum of 20 that are connected (share a side or a corner)

10	10	11	6	14	7	5	6
12	6	9	10	2	13	14	15
8	14	5	18	10	17	2	18
19	1	15	8	9	15	3	13
20	2	4	11	12	5	9	7
0	18	16	19	1	11	8	12

©brittany&lindsey

SEARCH FOR 100!

Circle all the numbers with a sum of 100 that are connected (share a side or a corner)

60	40	10	30	70	40	50	60
20	100	90	100	20	60	50	40
80	0	50	80	0	30	10	90
90	10	50	80	90	50	70	20
100	20	40	20	10	50	80	80
80	0	60	90	10	20	70	30

©brittany&lindsey

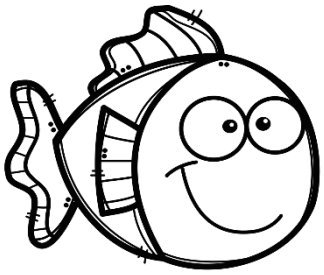

Addition Practice

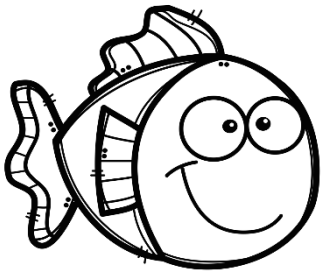

12 + 36 = 48	25 + 42 = 67
41 + 21 = 62	55 + 30 = 85
66 + 23 = 89	78 + 21 = 99

©brittany&lindsey

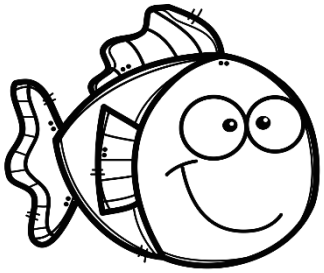

Addition Practice

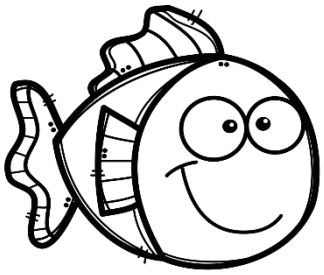

405 + 115 = 520	490 + 282 = 772
510 + 220 = 730	548 + 300 = 848
675 + 225 = 900	718 + 171 = 889

©brittany&lindsey

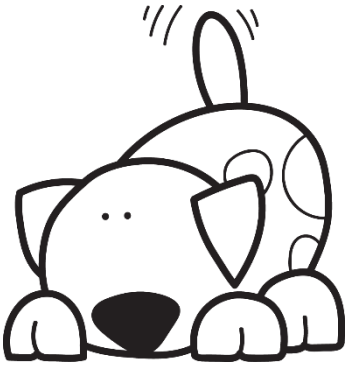

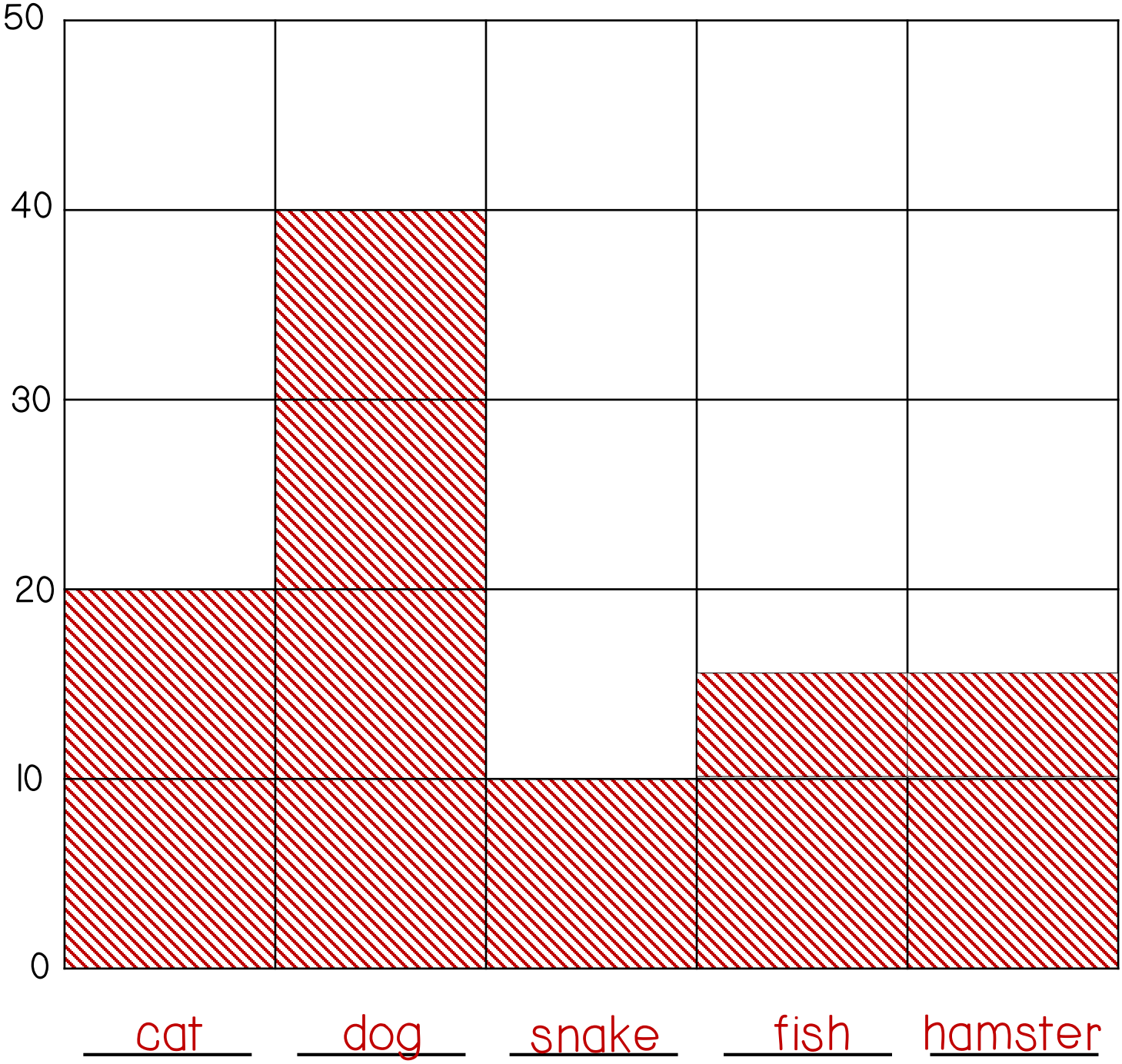

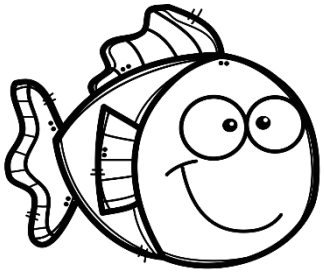

100 children were asked what their favorite pet was.
Create a bar graph using the responses below

Cat	20 students
Dog	40 students
Snake	10 students
Fish	15 students
Hamster	15 students

Subtraction Practice

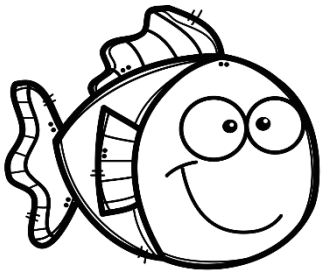

52 – 32 = 20	65 - 40 = 25
47 - 21 = 26	70 - 60 = 10
66 - 37 = 29	72 - 16 = 56

©brittany&lindsey

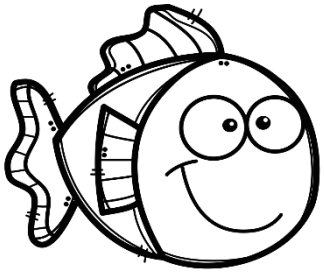

Subtraction Practice

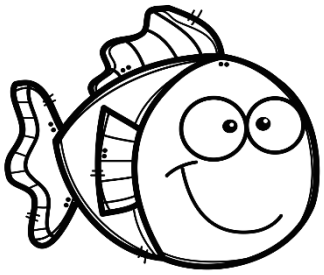

400 - 250 = 150	590 - 380 = 210
710 - 120 = 590	358 – 343 = 15
805 - 467 = 338	998 - 499 = 499

©brittany&lindsey

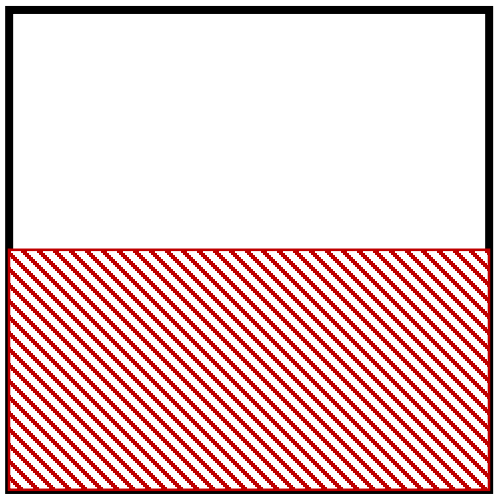

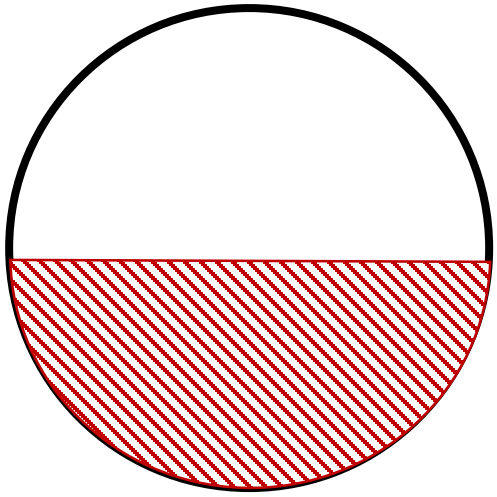

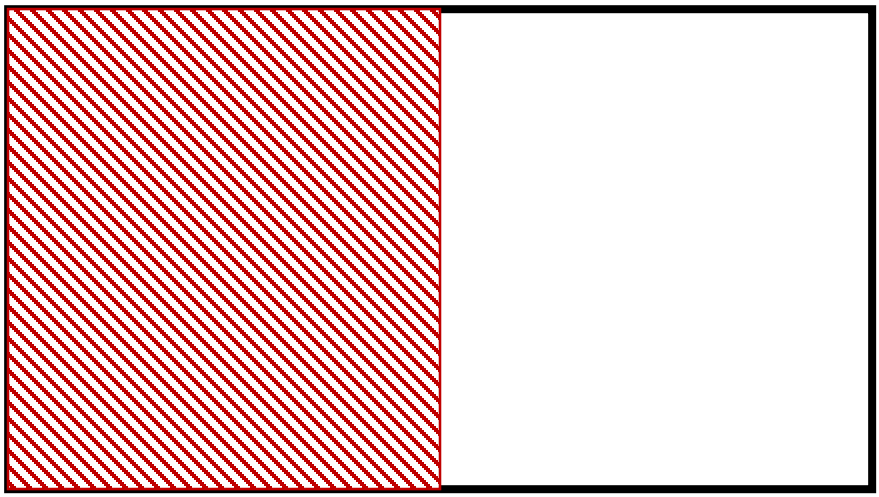

Draw lines to divide the shapes into equal parts

Then color $\frac{1}{2}$ of each shape

©brittany&lindsey

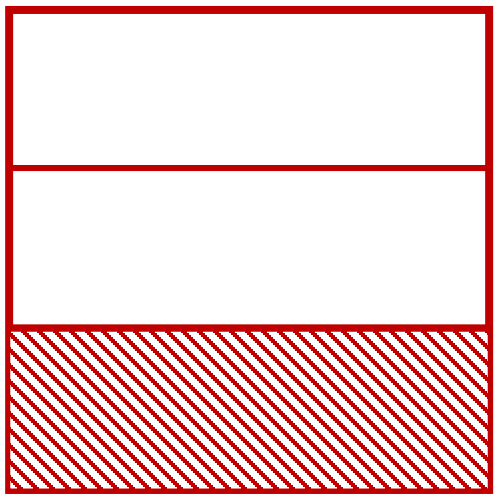

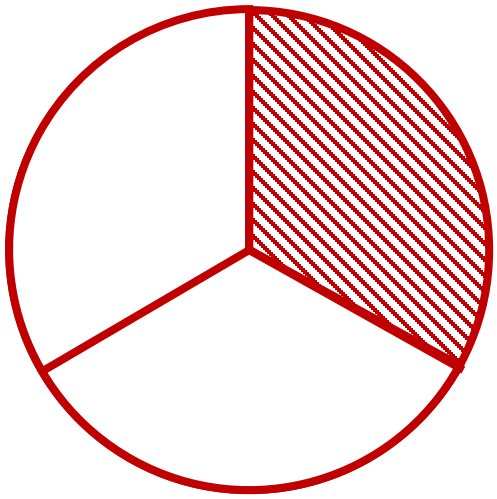

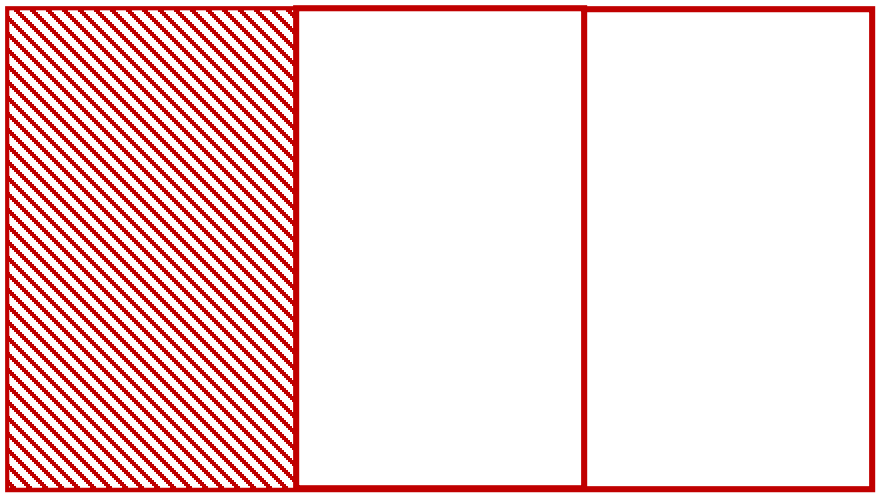

Draw lines to divide the shapes into equal parts

Then color $\frac{1}{3}$ of each shape

©brittany&lindsey

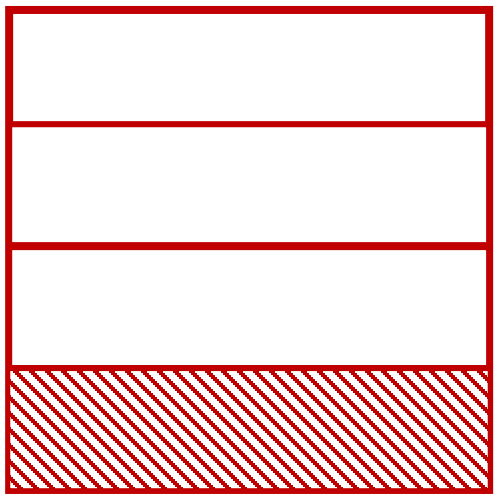

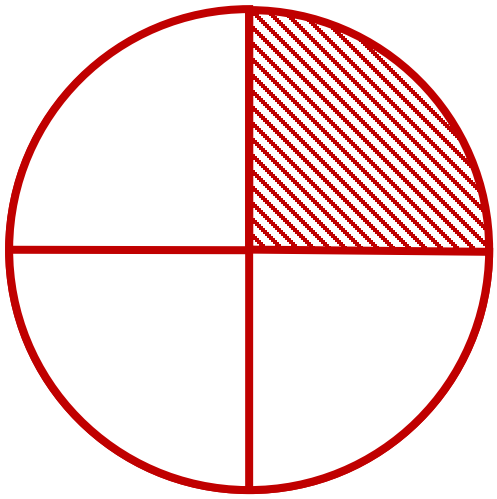

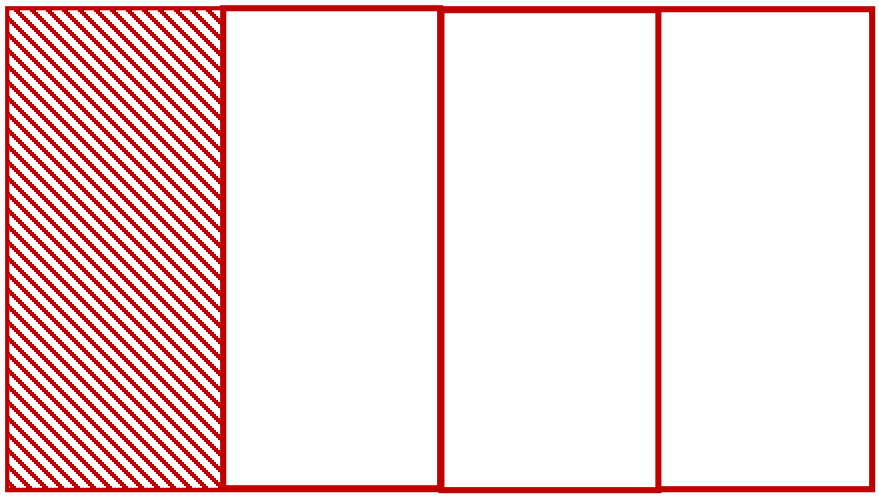

Draw lines to divide the shapes into equal parts

Then color $\frac{1}{4}$ of each shape

©brittany&lindsey

$$ HOW MUCH MONEY? $$

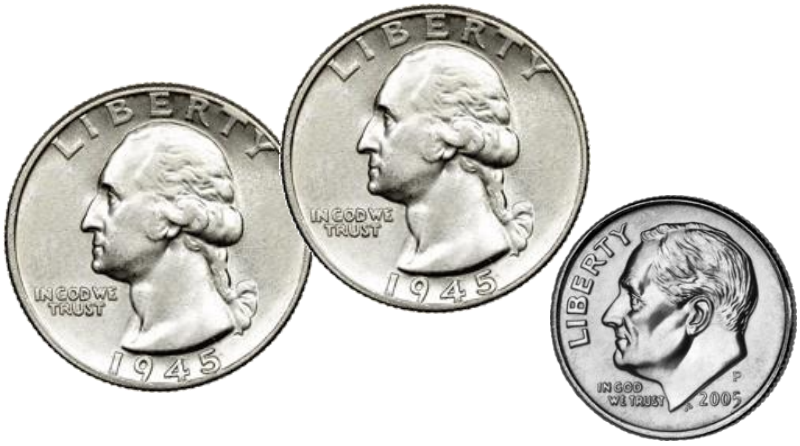

$0 . 6 0

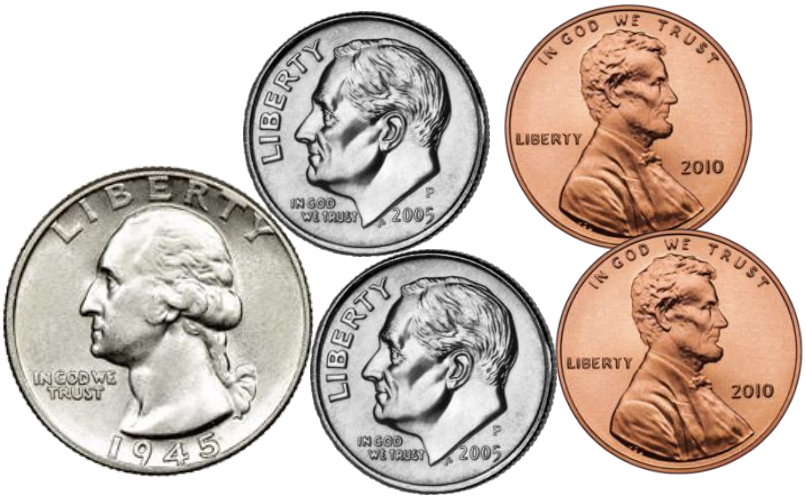

$0 . 4 7

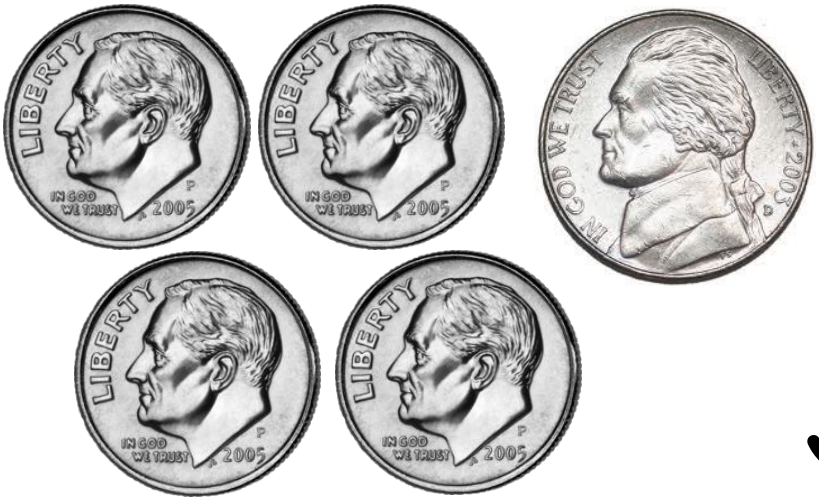

$0 . 4 5

©brittany&lindsey

$$ HOW MUCH MONEY? $$

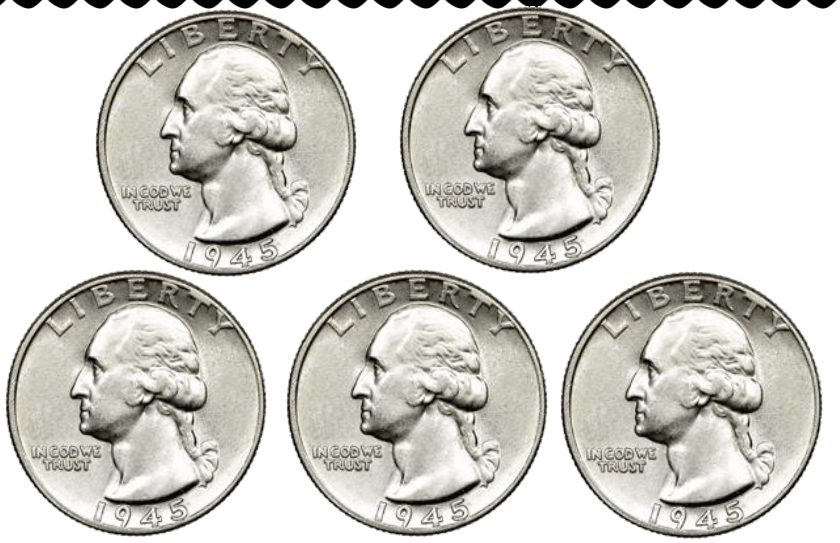

$1.25

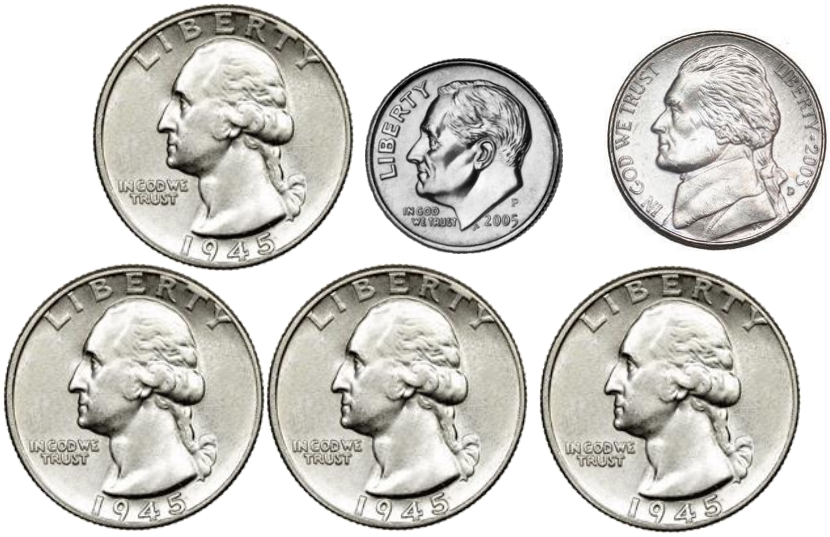

$1.15

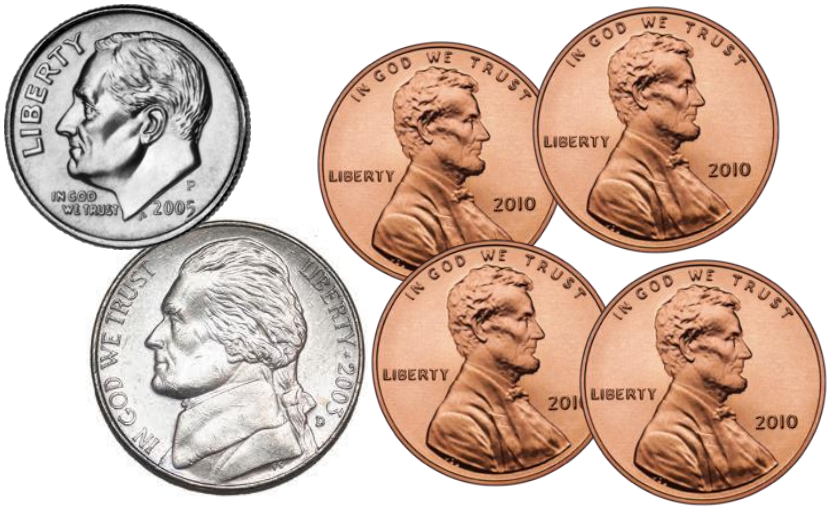

$0.19

©brittany&lindsey

Visit 123 for more math resources!

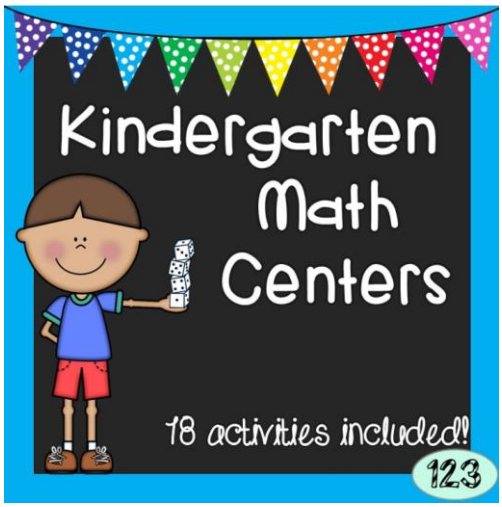

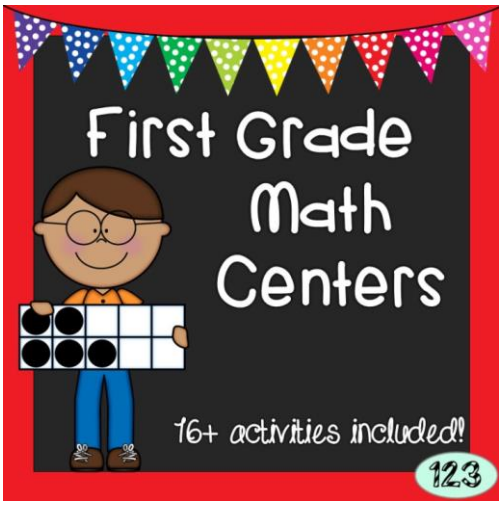

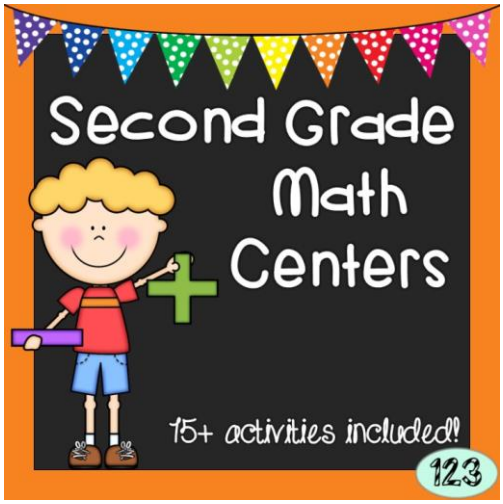

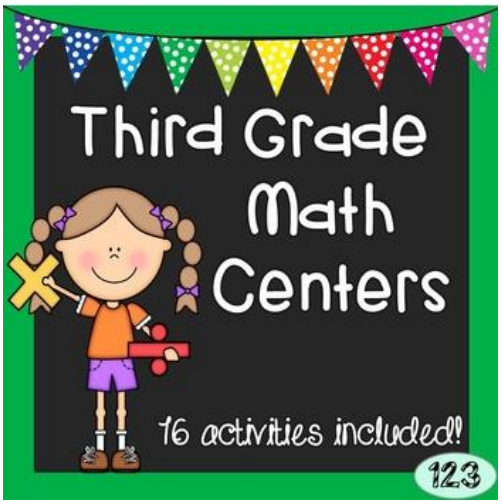

thank you

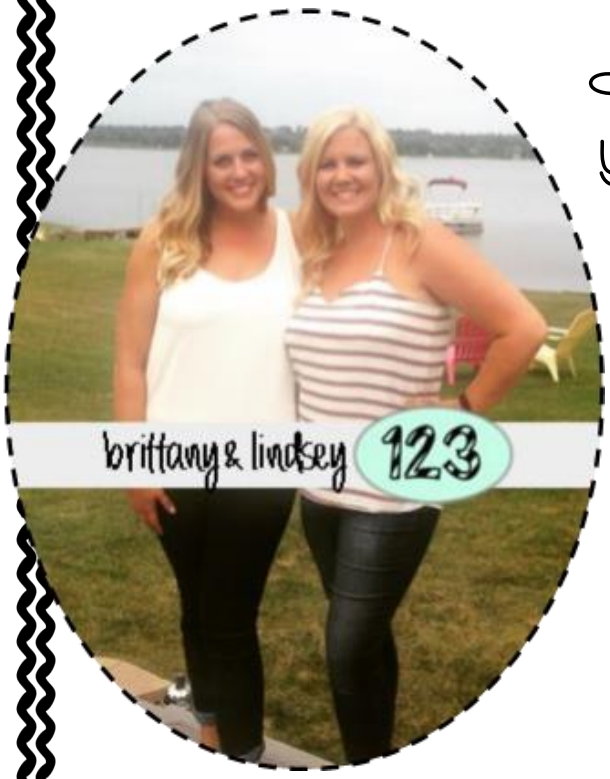

We are so thankful you downloaded our product. We hope you and your students enjoy it! If you have any questions or notice any errors please feel free to contact us. Be sure to follow us on TPT to receive updates when we post new bilingual resources that help support conceptual understandings in math!

terms of use

Each page of this product is copyrighted & intended for classroom use only. Please feel free to blog or post about the use of this product but be sure to give us credit when doing so

For latest updates be sure to follow us on:

TEACHERS pay TEACHERS

FOLLOW US ON Blogger

123